NAME _____ DATE _____

COMPARING

For each pair, write the number of items in each set. Circle the set with fewer items.

1)

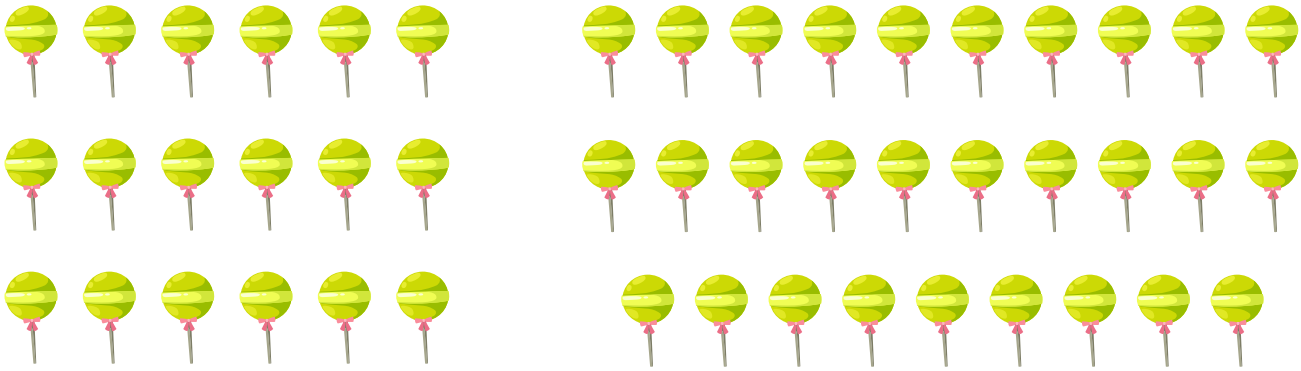

___ ___

2)

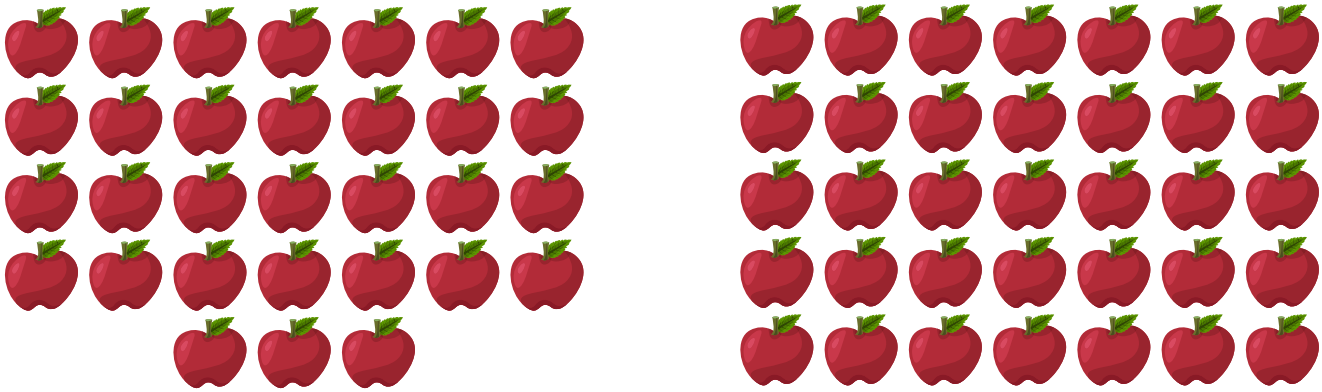

___ ___

3)

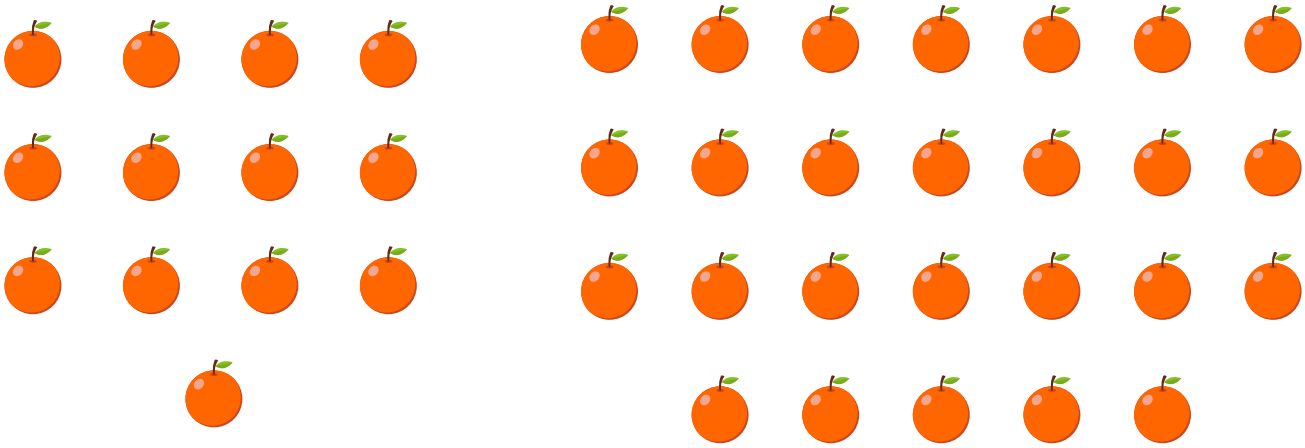

___ ___

edubuzzkids.com © 2013. All Rights Reserved.