NAME _____ DATE _____

SIMPLE FRACTIONS

Which shape matches the fraction.

1. Which shape matches the fractions 1/2?

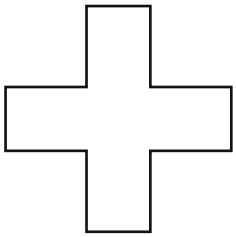

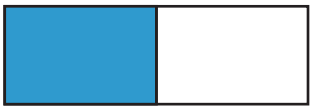

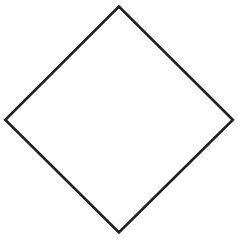

2. Which shape matches the fraction 1/3?

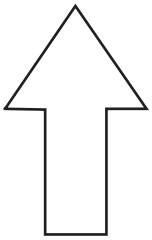

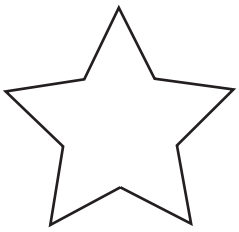

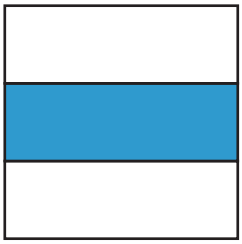

3. Which shape matches the fraction 1/4?

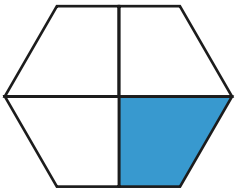

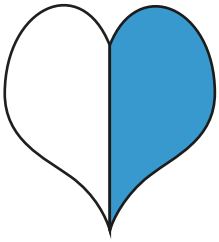

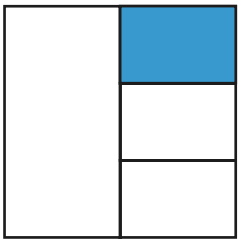

4. Which shape matches the fraction 1/5?

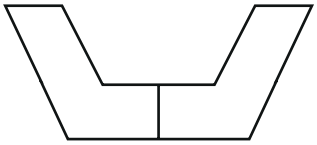

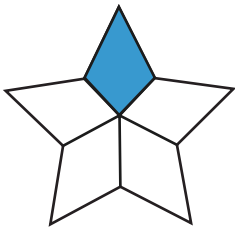

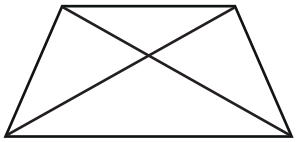

edubuzzkids.com © 2013. All Rights Reserved.