NAME _____ DATE _____

MEASUREMENTS OF VARIOUS OBJECTS

Measurements of animals.

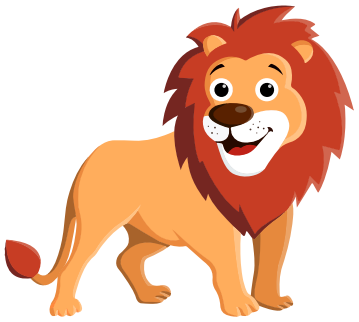

The lion sticker is ___ centimeter cubes long.

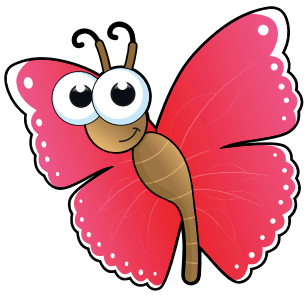

The butterfly sticker is ___ centimeter cubes long.

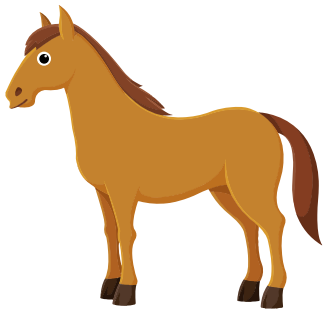

The horse sticker is ___ centimeter cubes long.

edubuzzkids.com © 2013. All Rights Reserved.