NAME _____ DATE _____

WAYS TO MAKE 7!

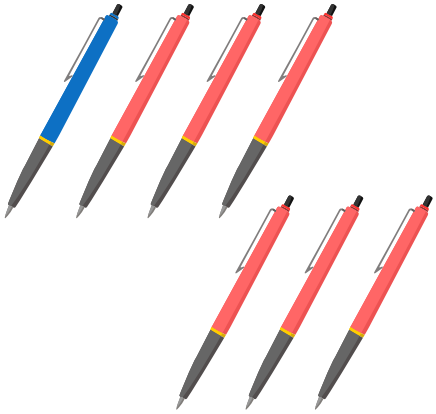

Use the picture to help you write all of the different ways to make 7.

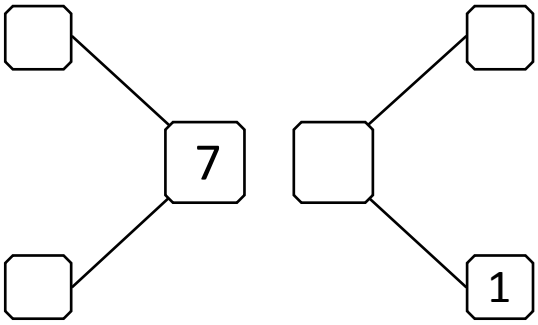

1 + ☐

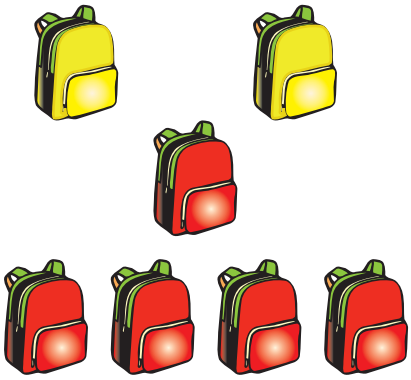

☐ + 1

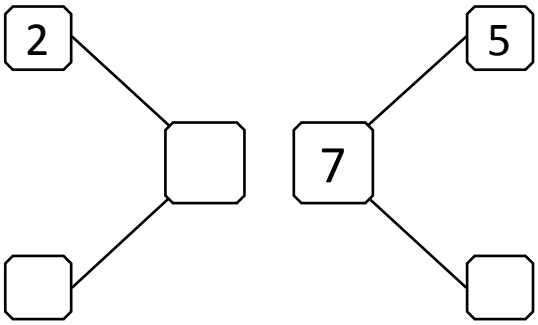

2 + ☐

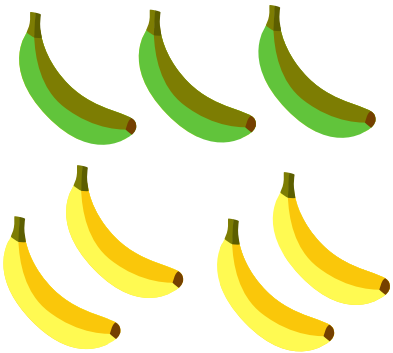

5 + ☐

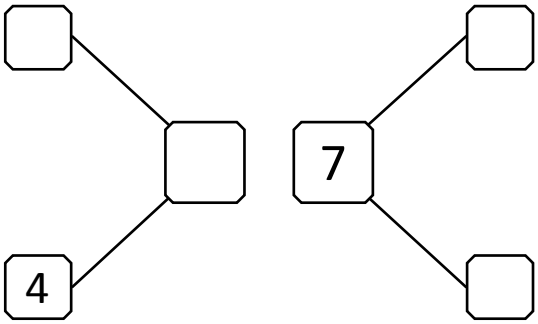

3 + ☐

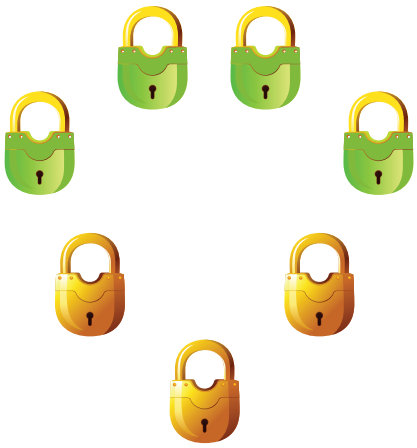

4 + ☐

☐ + 3

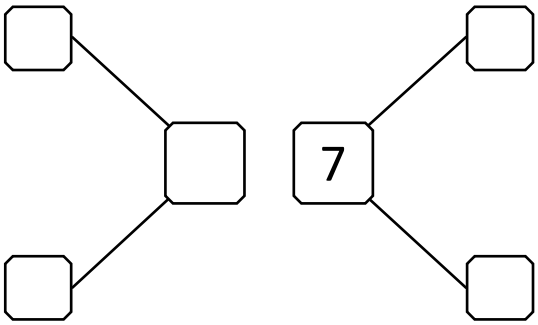

3 + ☐

edubuzzkids.com © 2013. All Rights Reserved.