




NAME _____

DATE _____

COUNTING TENS AND ONES


Circle ten. How many tens and ones?

1.



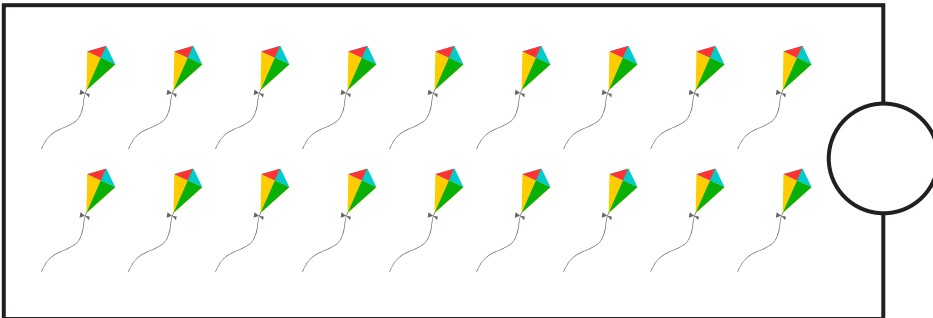
is the same as
__ ten and __ ones.

2.



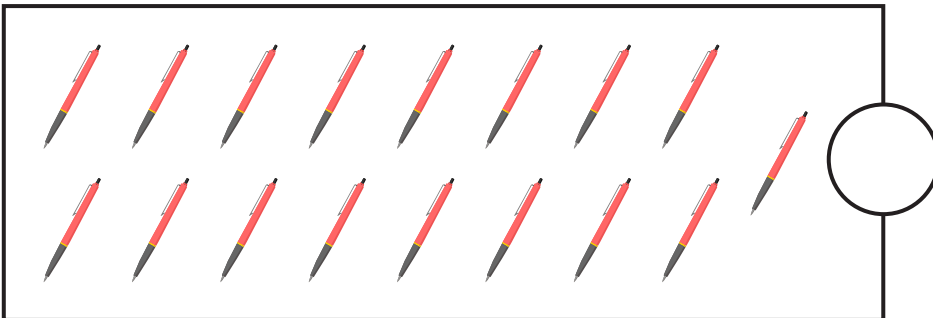
is the same as
__ ten and __ ones.

3.



is the same as
__ ten and __ ones.

4.



is the same as
__ ten and __ ones.