NAME _____ DATE _____

WAYS TO MAKE 3

Use the picture to help you write all of the different ways to make 3 using subtraction.

1)

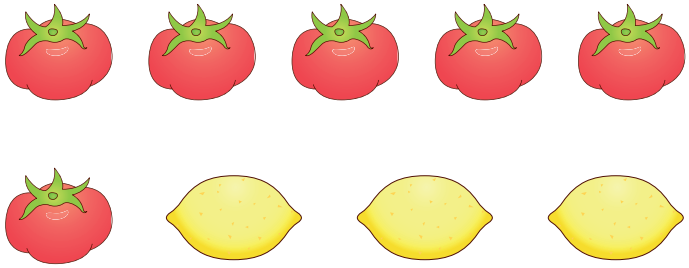

9 – ☐

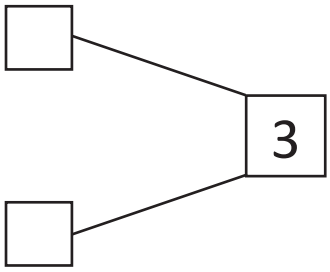

2)

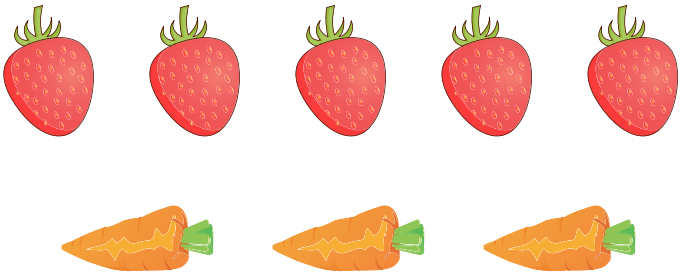

8 – ☐

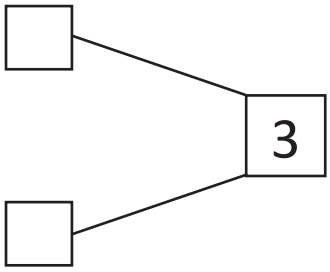

3)

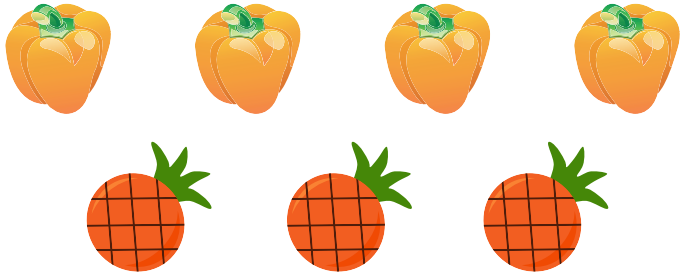

7 – ☐

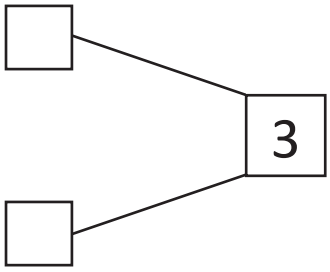

4)

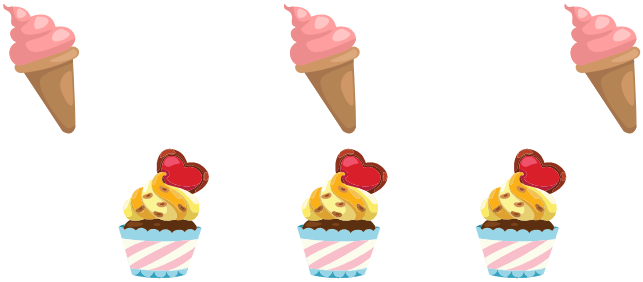

6 – ☐

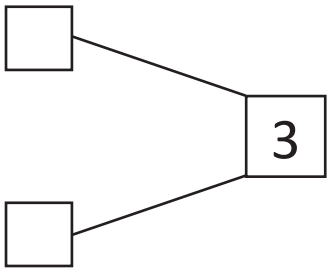

5)

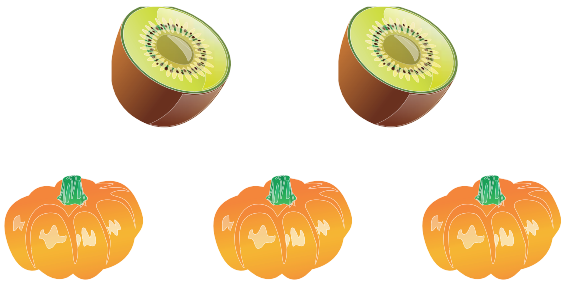

5 – ☐

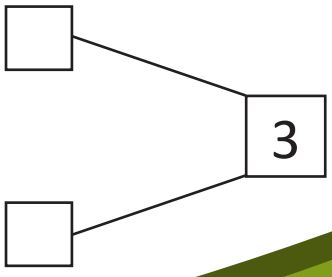

edubuzzkids.com © 2013. All Rights Reserved.