NAME _____ DATE _____

SUBTRACTIONS

Round 10 and subtract.

17 − 8 = __.

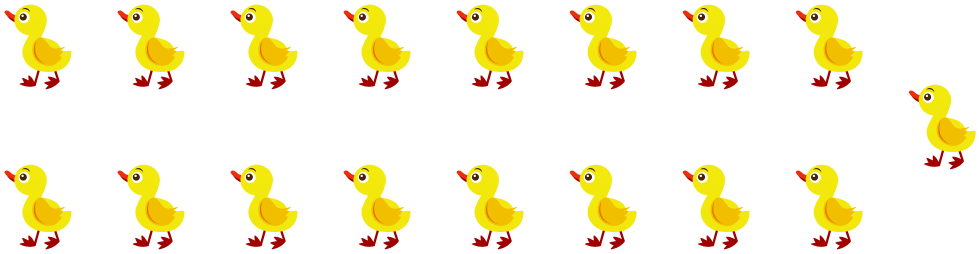

16 − 8 = __.

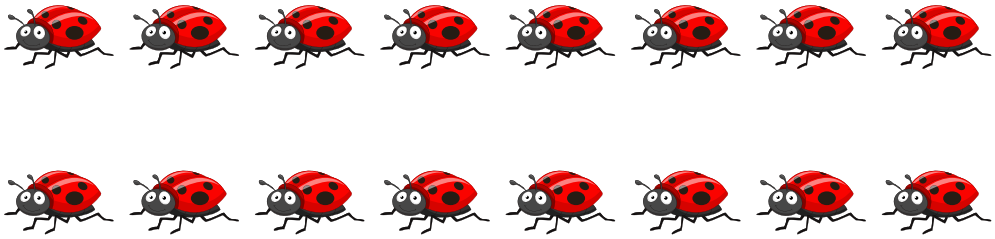

18 − 8 = ___.

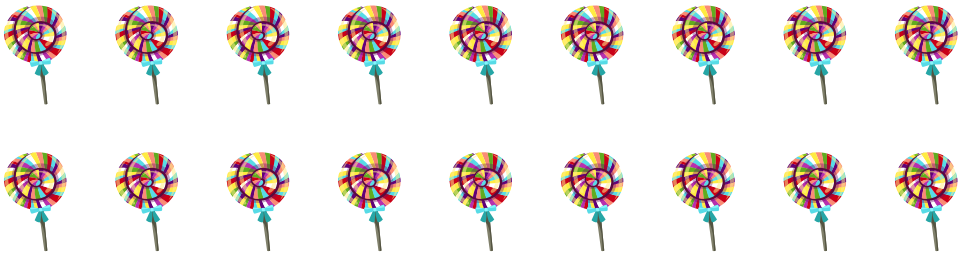

12 − 8 = __.

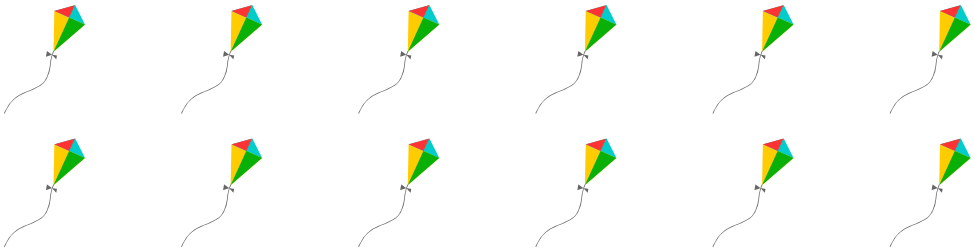

15 − 8 = __.

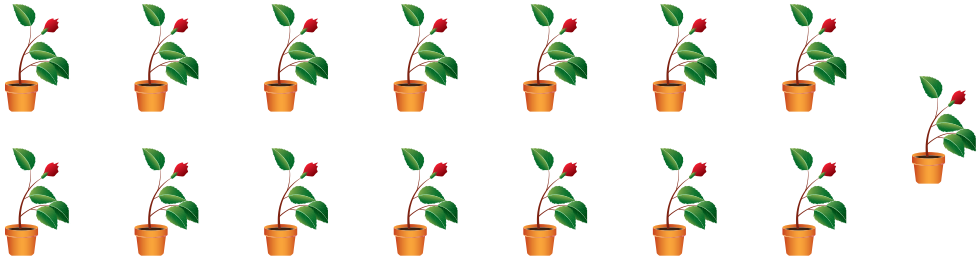

edubuzzkids.com © 2013. All Rights Reserved.