NAME _____ DATE _____

SUBTRACTIONS

Round 10 and subtract.

11 − 8 = __.

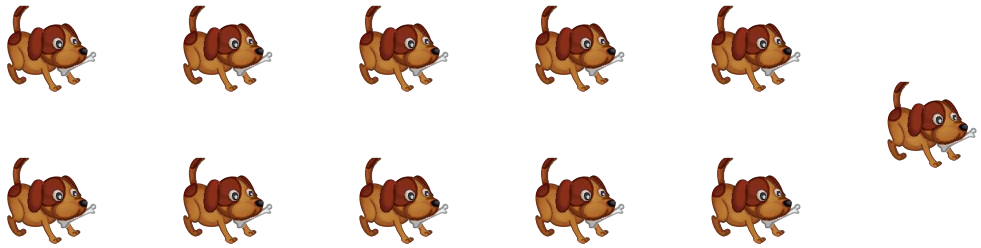

13 − 8 = __.

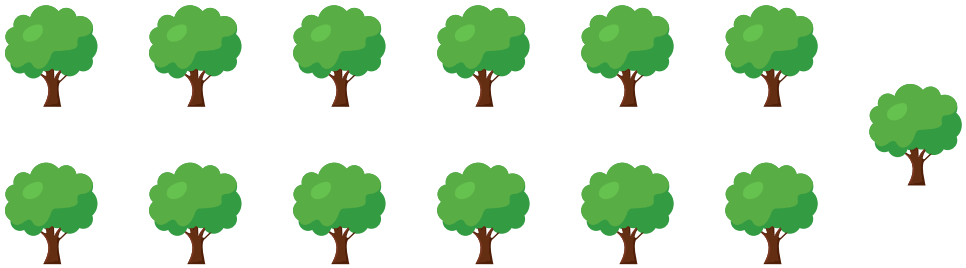

19 − 8 = ___.

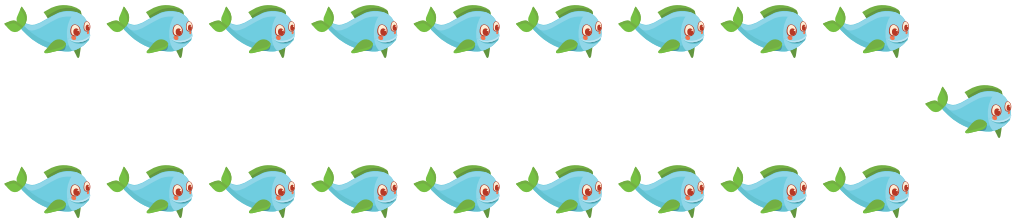

14 − 8 = __.

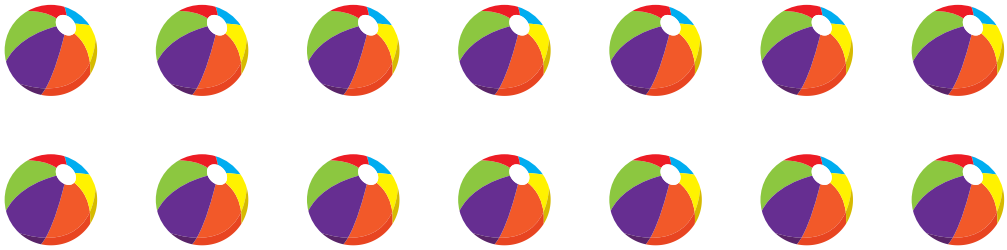

16 − 8 = __.

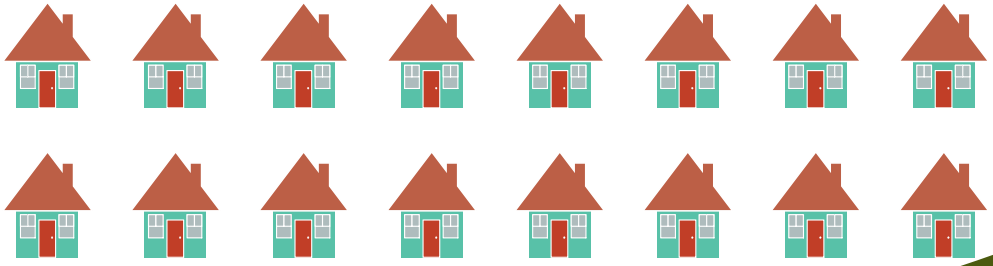

edubuzzkids.com © 2013. All Rights Reserved.