NAME _____ DATE _____

SUBTRACTIONS

Round 10 and subtract.

15 − 8 = __.

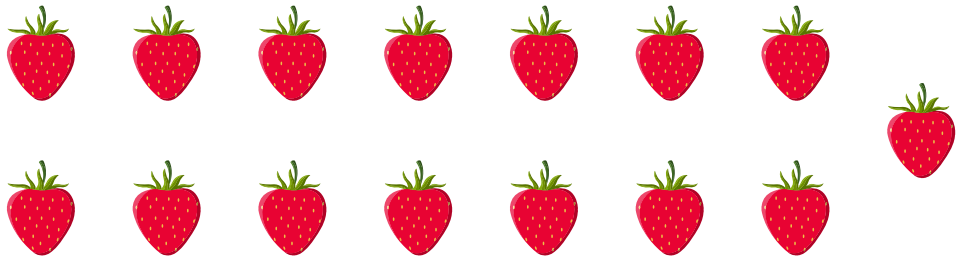

12 − 8 = __.

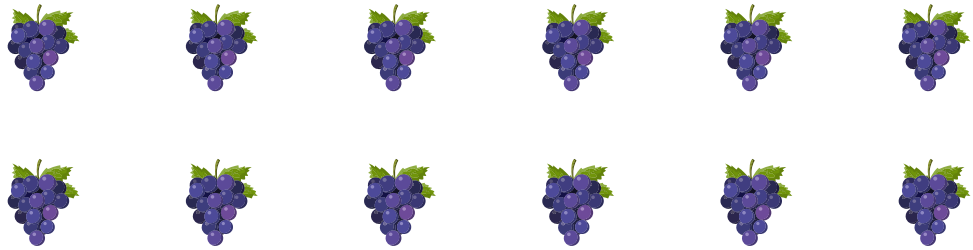

11 − 8 = __.

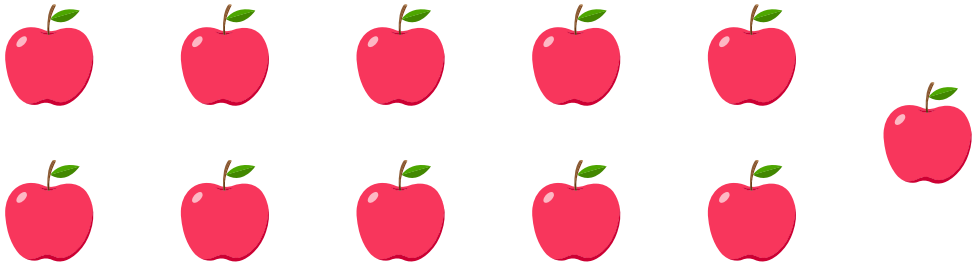

16 − 8 = __.

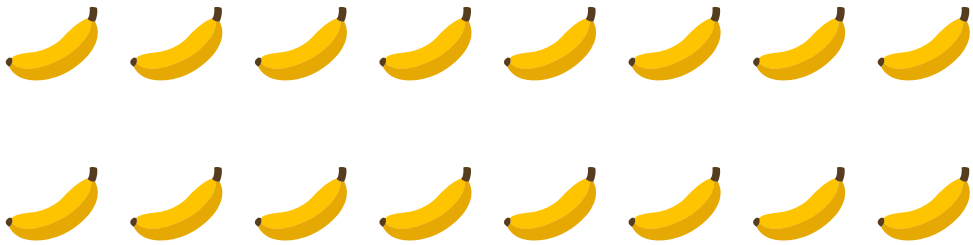

12 − 8 = __.

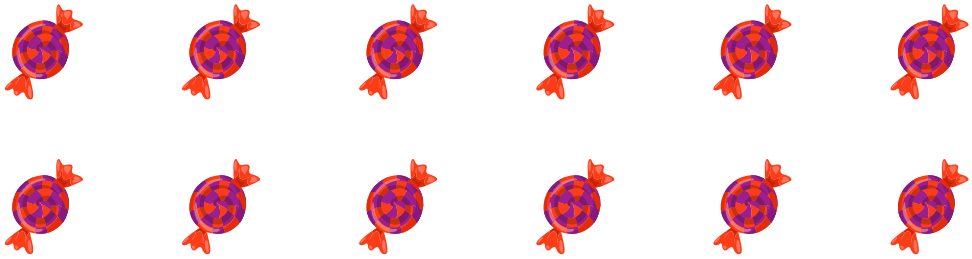

edubuzzkids.com © 2013. All Rights Reserved.