NAME _____ DATE _____

MEASUREMENT AND ESTIMATION

Measure various objects using centimeter rulers and meter sticks.

1) Measure 5 things in the class room with a centimeter ruler. List the five things and the length in centimeters.

Object and its name	Length in centimeters
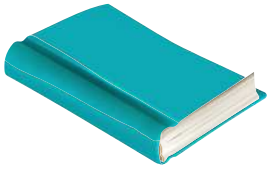 Book	20 centimeters.
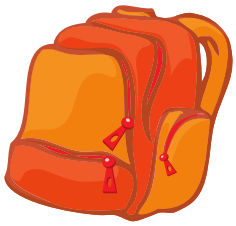 Bag	____ centimeters.
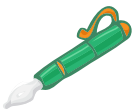 Pen	____ centimeters.
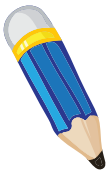 Pencil	____ centimeters.
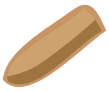 Chalk piece	___ centimeters.

edubuzzkids.com © 2015. All Rights Reserved.