NAME _____ DATE _____

MEASUREMENTS OF DIFFERENT OBJECTS

Measure the objects below with an inch tile. Record the measurements in the table provided.

Objects	Measurement
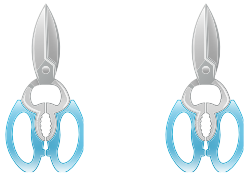	5 inches.
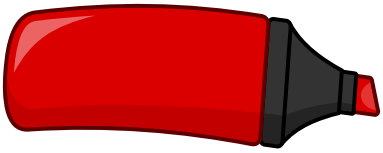	___ inches.
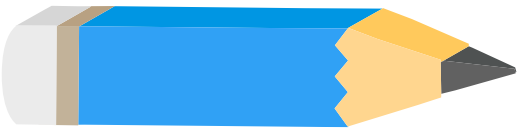	___ inches.
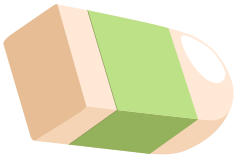	___ inches.
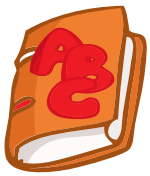	___ inches.
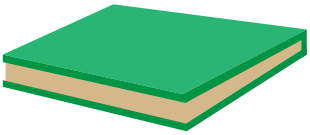	___ inches.
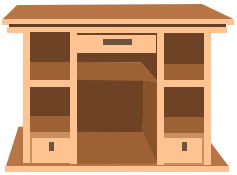	___ inches.
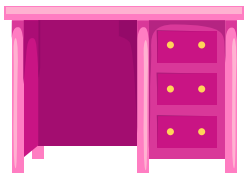	___ inches.

NOTE: These measurements are not exactly correct just for the model. Pupils may measure real objects themselves and record it.

edubuzzkids.com © 2015. All Rights Reserved.