NAME _____ DATE _____

USING NUMBERS IN DIFFERENT FORMS

Model numbers with more than 9 ones, write in expanded, unit, numeral and word forms.

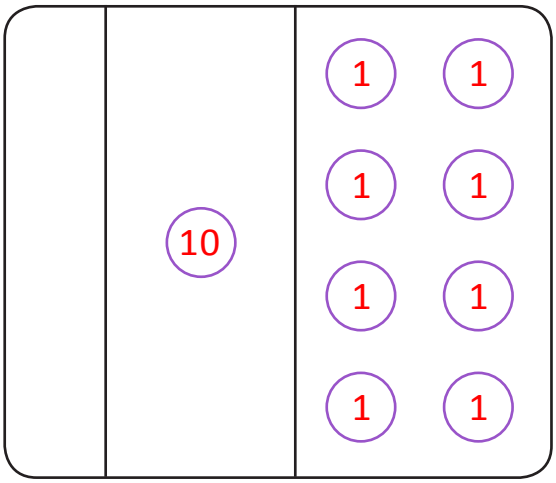

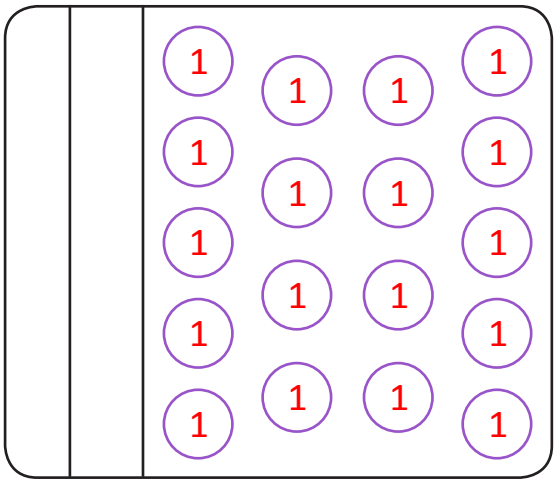

Example:

A	B
Draw 18 using tens and ones	Draw 18 using only ones

_1_ ten _8_ ones.

_18_ ones.

Basing on the above example do the following problems.

1)

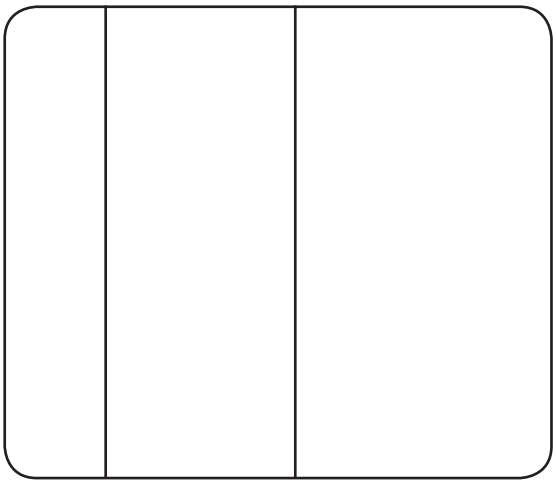

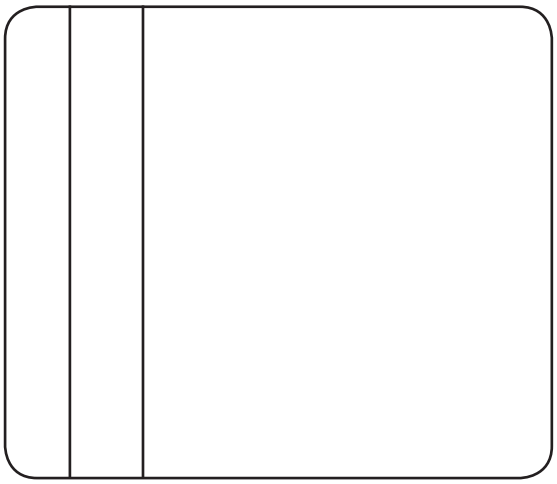

A	B
Draw 16 using tens and ones	Draw 16 using only ones

___ ten ___ ones.

____ ones.

edubuzzkids.com © 2015. All Rights Reserved.