NAME _____ DATE _____

COMPARING

For each pair, write the number of items in each set. Circle the set with fewer items.

1)

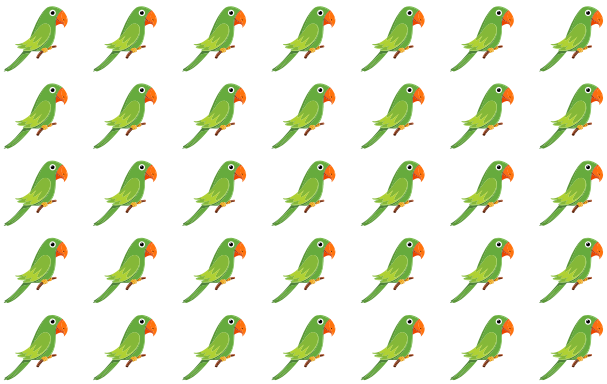

___

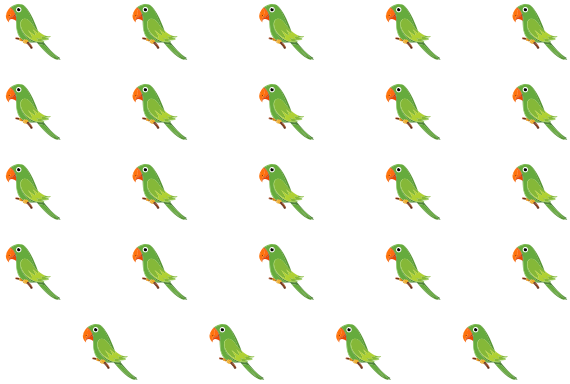

___

2)

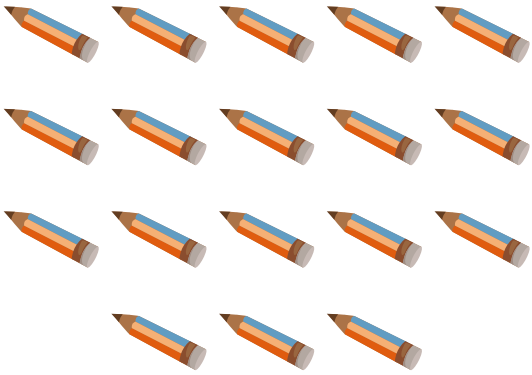

___

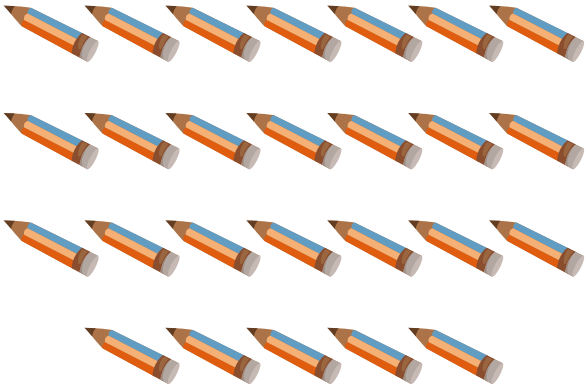

___

3)

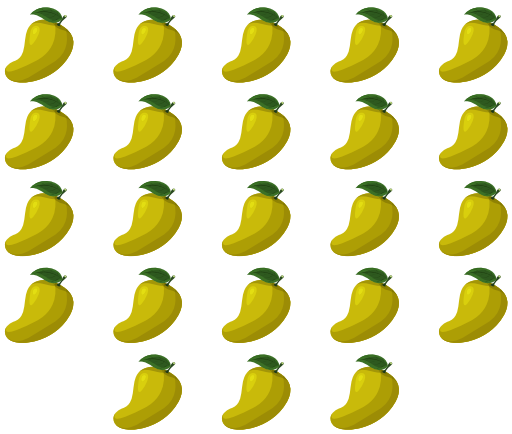

___

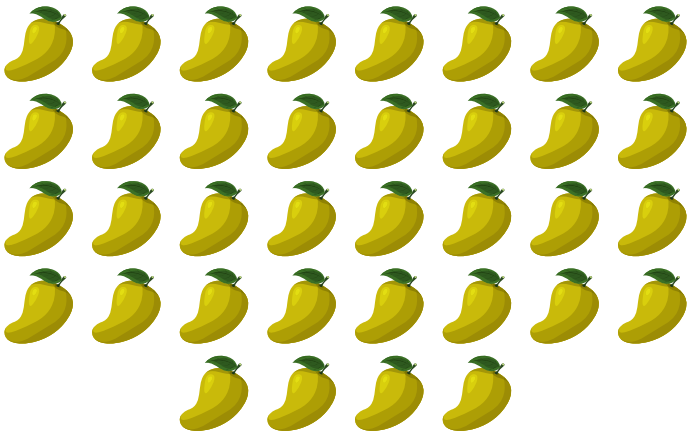

___

edubuzzkids.com © 2013. All Rights Reserved.