NAME _____ DATE _____

COMPARING

Write the number and circle the set that is greater in each pair. Say a statement to compare the two sets.

Example:

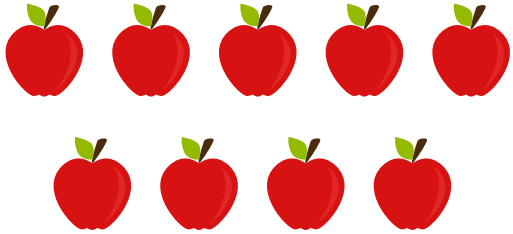

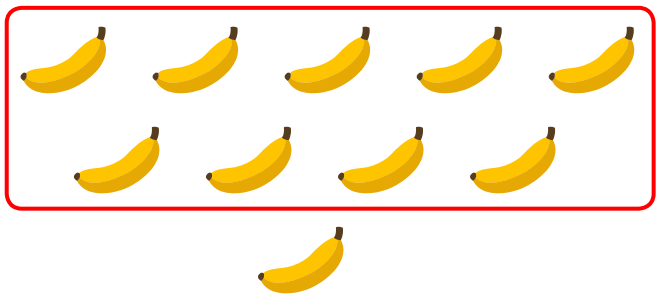

9 10

10 bananas is greater than 9 apples.

1)

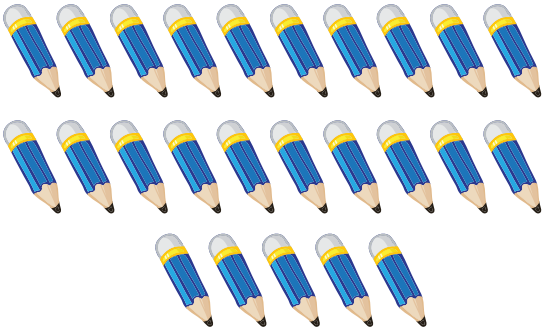

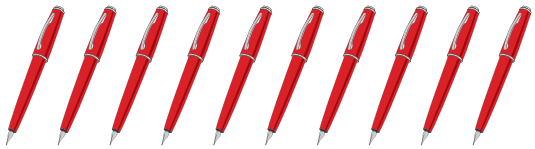

___ ___

_____

2)

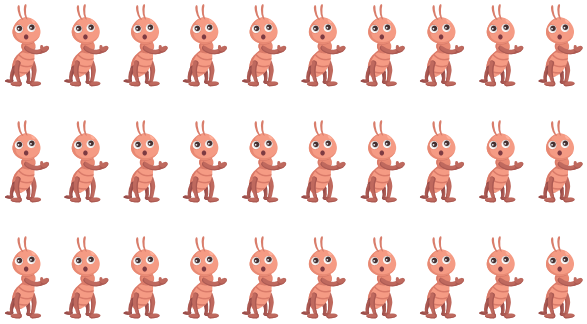

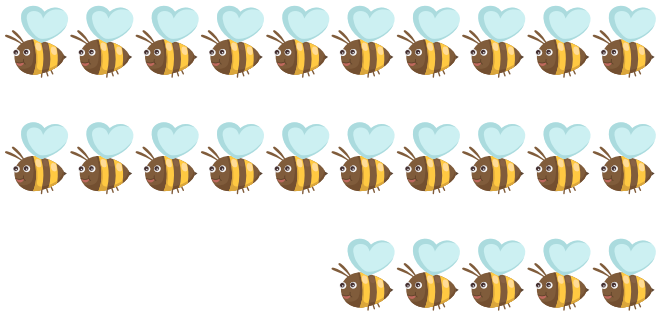

___ ___

_____

edubuzzkids.com © 2013. All Rights Reserved.