NAME _____ DATE _____

COMPARING LENGTHS

Which is small ? Circle the smaller picture.

1)

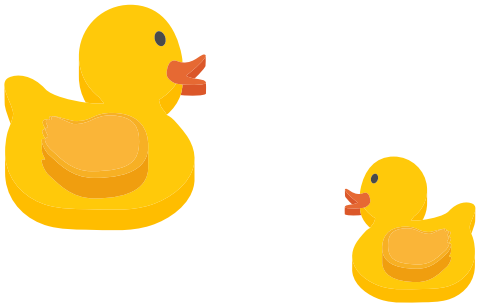

5)

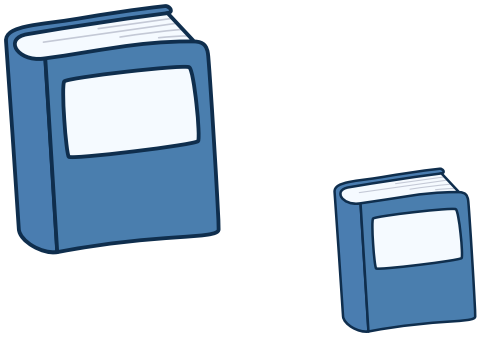

2)

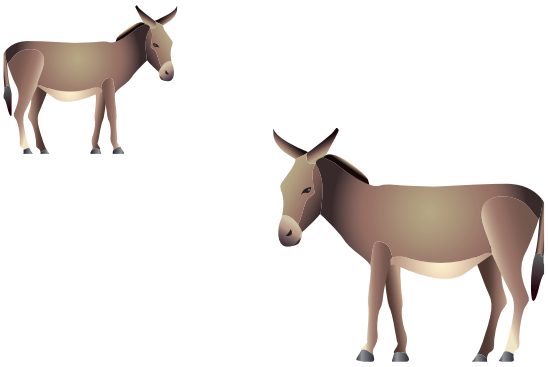

6)

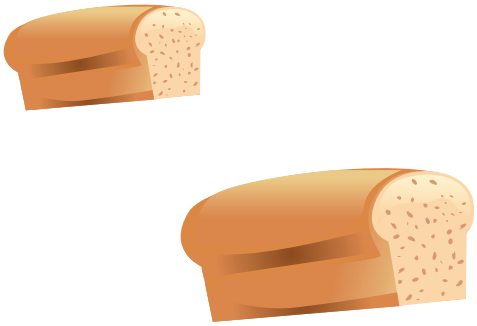

3)

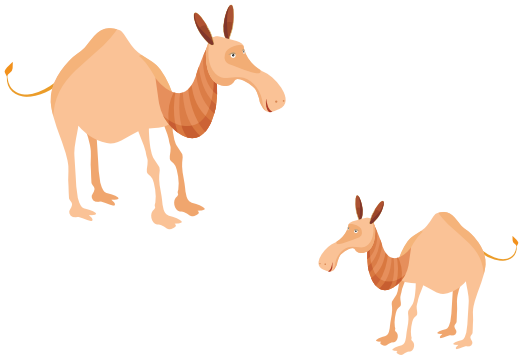

7)

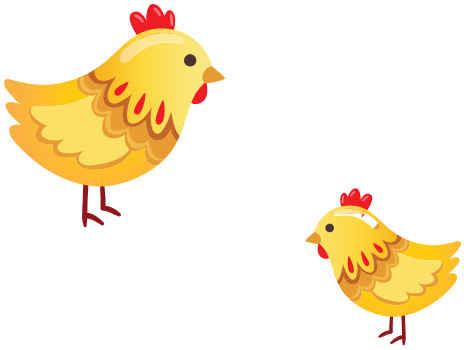

4)

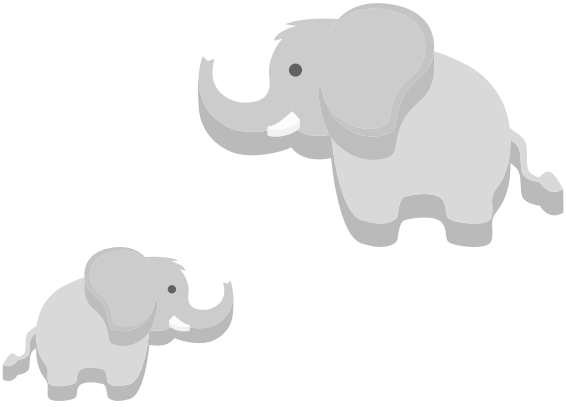

8)

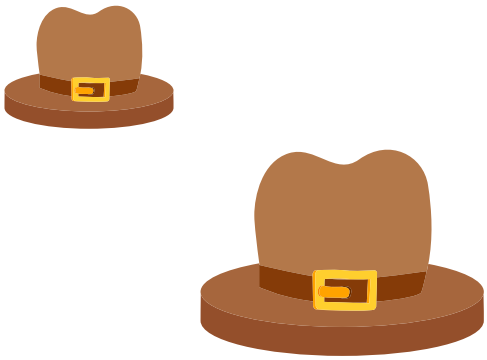

edubuzzkids.com © 2013. All Rights Reserved.