




NAME _____

DATE _____

ADDING COIN VALUES

Use the Dimes and Pennies to complete the place value charts and the number sentences.

1)



Two dimes and eight pennies are shown. Below them are three place value charts for addition.

Tens	Ones


+

Tens	Ones

=

Tens	Ones

2)



One dime, four pennies, and one dime plus one penny are shown. Below them are three place value charts for addition.

Tens	Ones


+

Tens	Ones

=

Tens	Ones

3)



Two dimes and five pennies plus one dime and four pennies are shown. Below them are three place value charts for addition.

Tens	Ones

+

Tens	Ones

=

Tens	Ones