NAME _____ DATE _____

DRAW MINUTES HAND

Draw the minute hand for the time given.

Example:

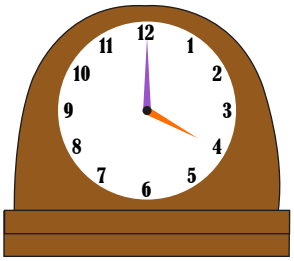

4 o' clock

5 : 30

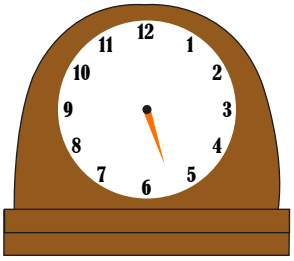

8 o' clock

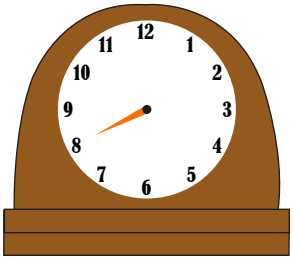

2 : 30

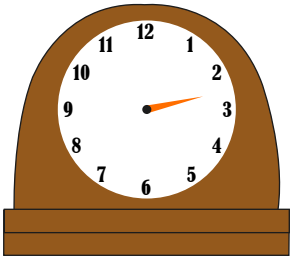

9 : 30

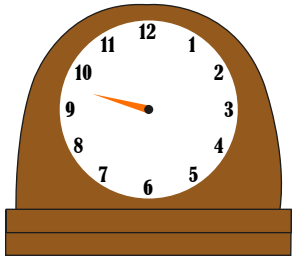

10 o' clock

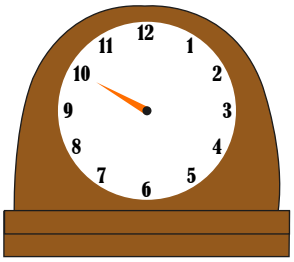

3 : 30

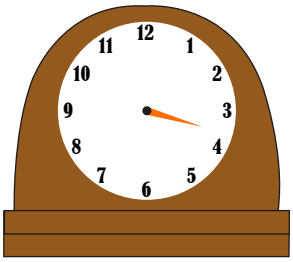

6 o' clock

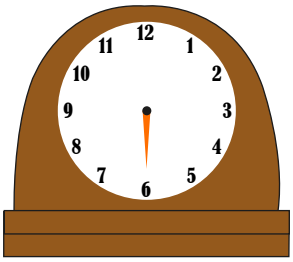

6 : 30

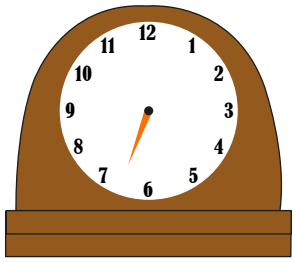

2 o' clock

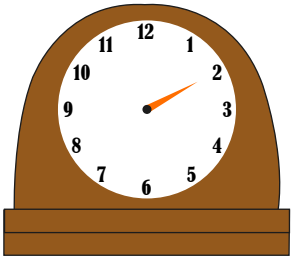

7 : 30

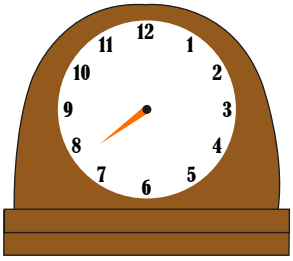

11 o' clock

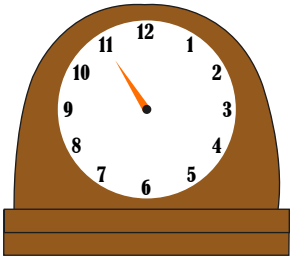

10 : 30

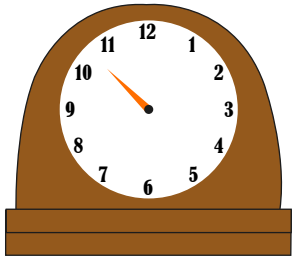

edubuzzkids.com © 2013. All Rights Reserved.