




NAME _____

DATE _____


DRAW MINUTES HAND

Draw the minute hand for the time given.


4 : 30




5 o' clock




3 o' clock




7 o' clock




8 : 30




9 o' clock



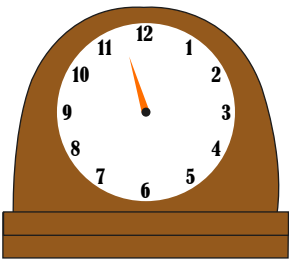
6 : 30




1 : 00




11 : 30




5 o' clock




12 : 00




8 : 00




1 : 30



6 : 00



4 : 00



12 : 30

