NAME _____ DATE _____

ADDITION DOUBLES

Count the blocks. Then complete the addition sentence to show the sum of two equal groups.

1)

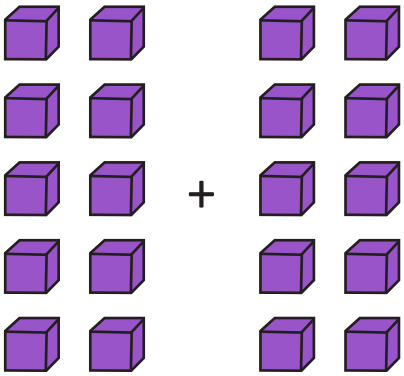

☐ + ☐ = ☐

2)

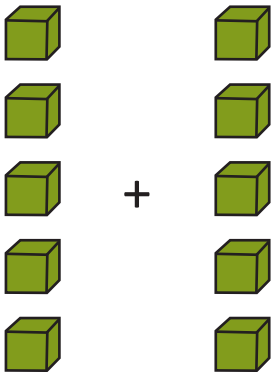

☐ + ☐ = ☐

3)

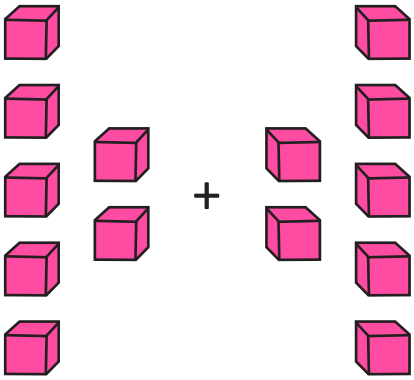

☐ + ☐ = ☐

4)

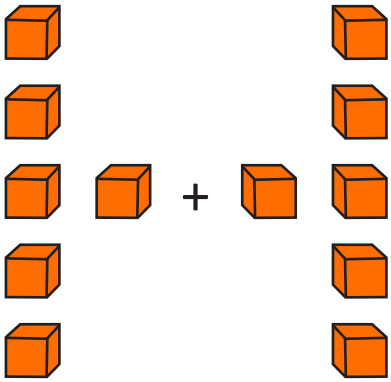

☐ + ☐ = ☐

5)

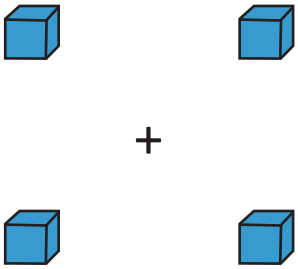

☐ + ☐ = ☐

6)

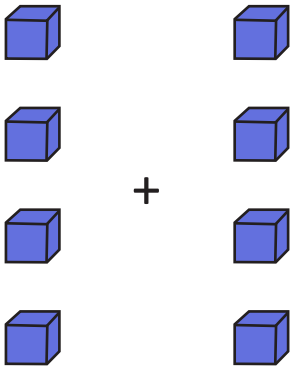

☐ + ☐ = ☐

edubuzzkids.com © 2013. All Rights Reserved.