NAME _____ DATE _____

ADDITION (USING QUICK TENS AND ONES)

Fill in the missing number to match the picture.
Write the matching number bond.
Examples:

a)

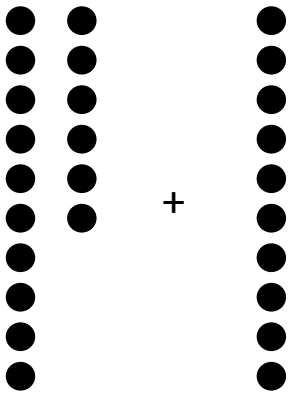

16 + 10 = 26

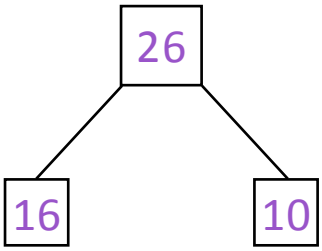

b)

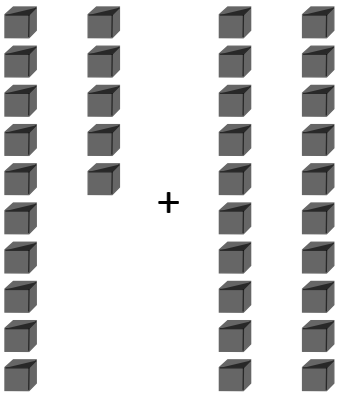

15 + 20 = 35

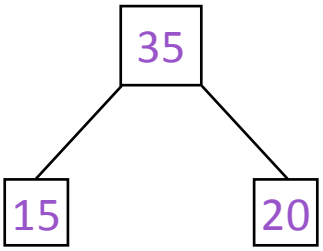

1)

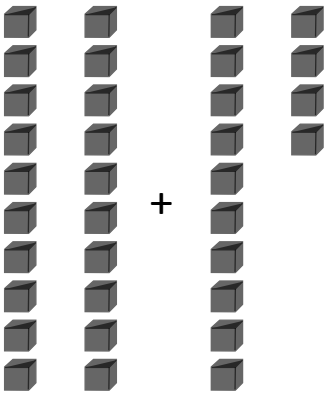

20 + 14 = ____

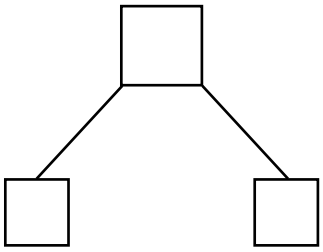

2)

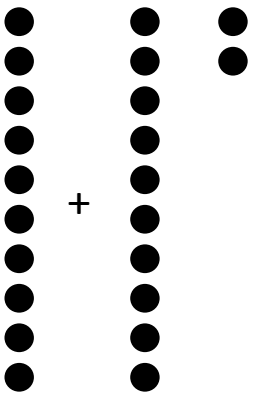

10 + 12 = ____

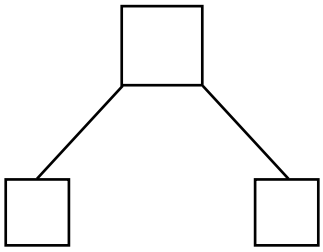

3)

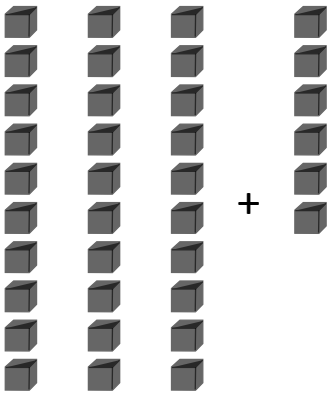

30 + 6 = ____

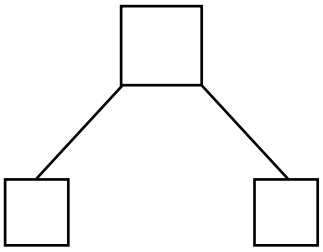

edubuzzkids.com © 2013. All Rights Reserved.