NAME _____ DATE _____

WAYS TO MAKE 6!

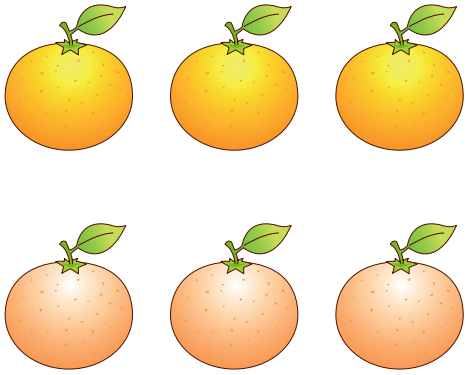

Use the picture to help you write all of the different ways to make 6.

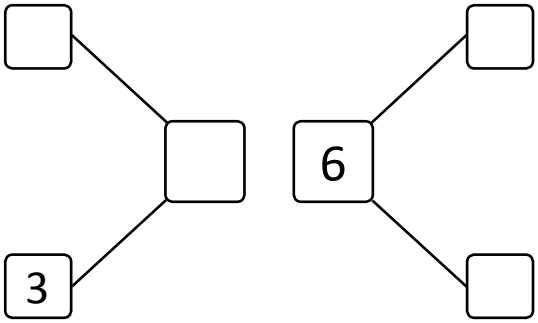

☐ + 3

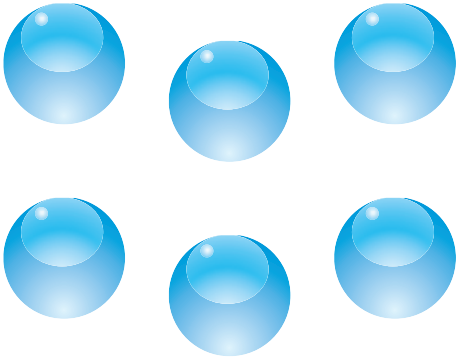

3 + ☐

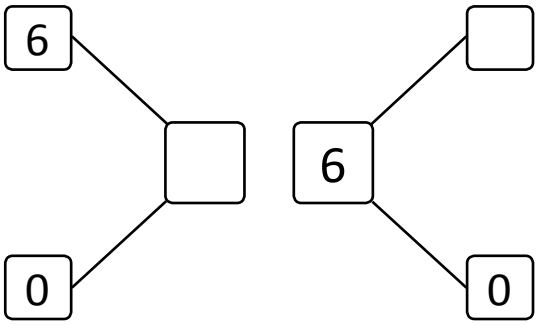

☐ + 0

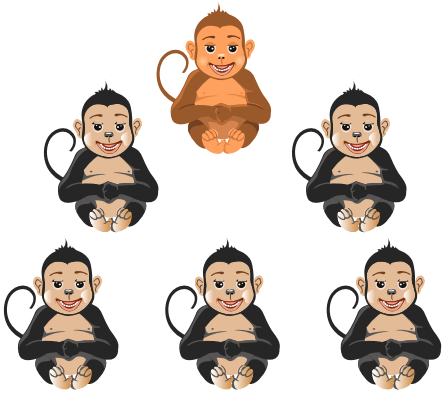

☐ + 6

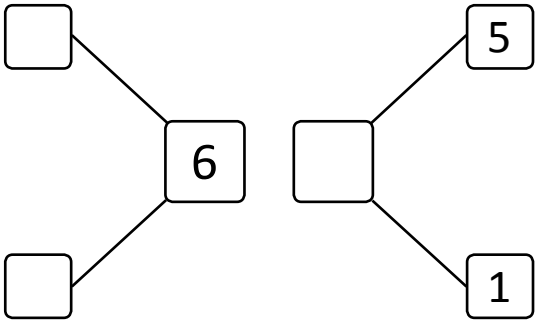

1 + ☐

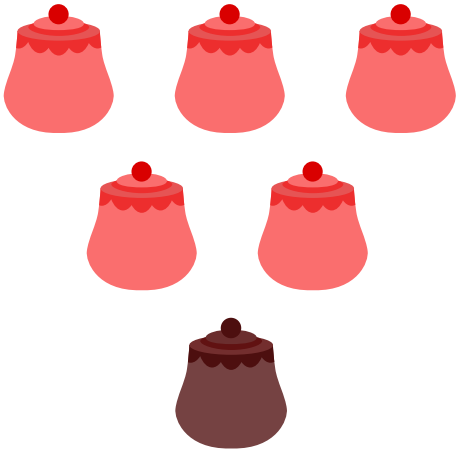

☐ + 1

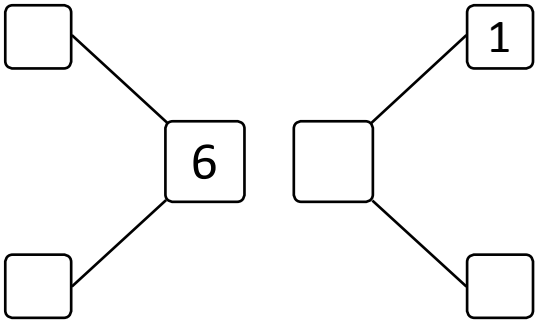

5 + ☐

1 + ☐

edubuzzkids.com © 2013. All Rights Reserved.