NAME _____ DATE _____

WAYS TO MAKE 7!

Use the picture to help you write all of the different ways to make 7.

Example:

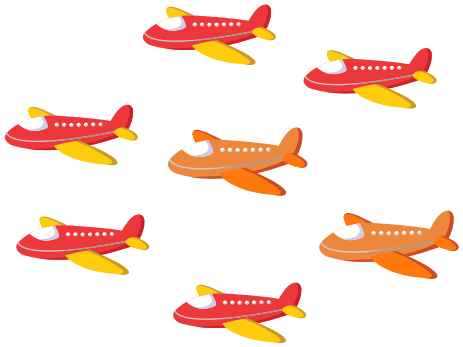

5 + 2

2 + 5

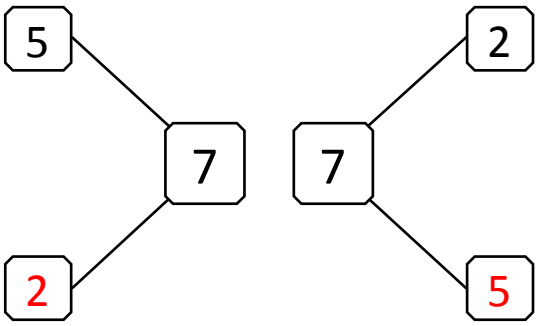

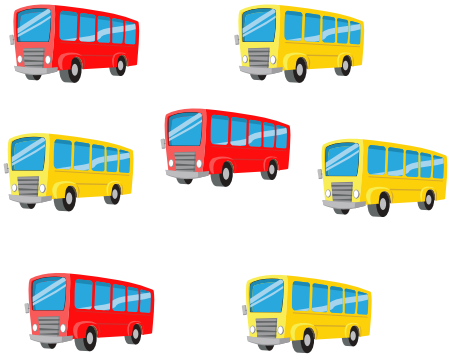

3 + ☐

4 + ☐

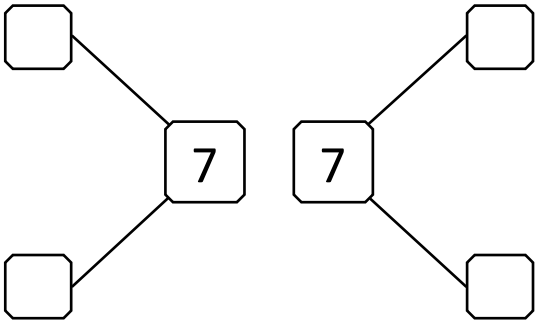

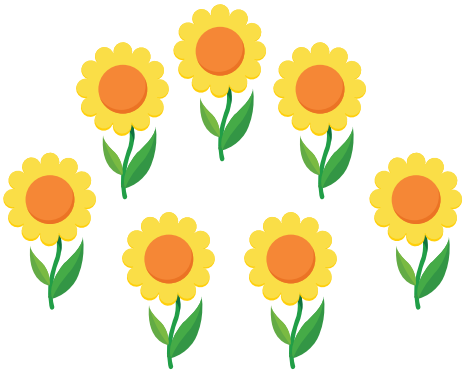

7 + ☐

0 + ☐

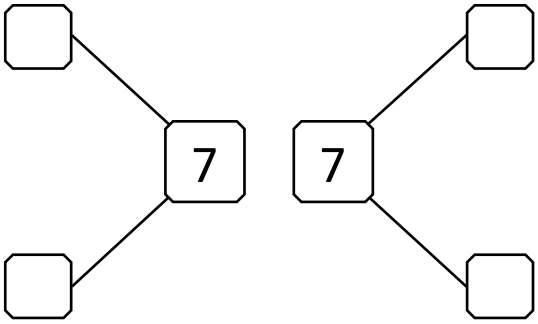

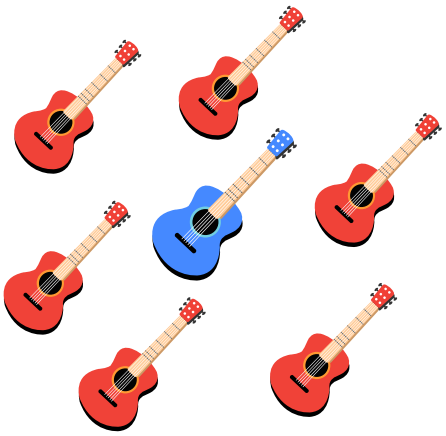

6 + ☐

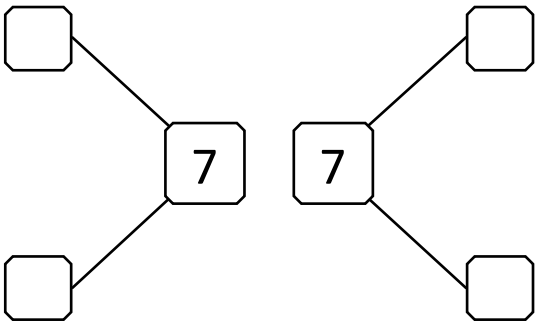

1 + ☐

edubuzzkids.com © 2013. All Rights Reserved.