NAME _____ DATE _____

COUNTING BY TENS - UP TO 40

Circle group of 10 and write the number.

1)

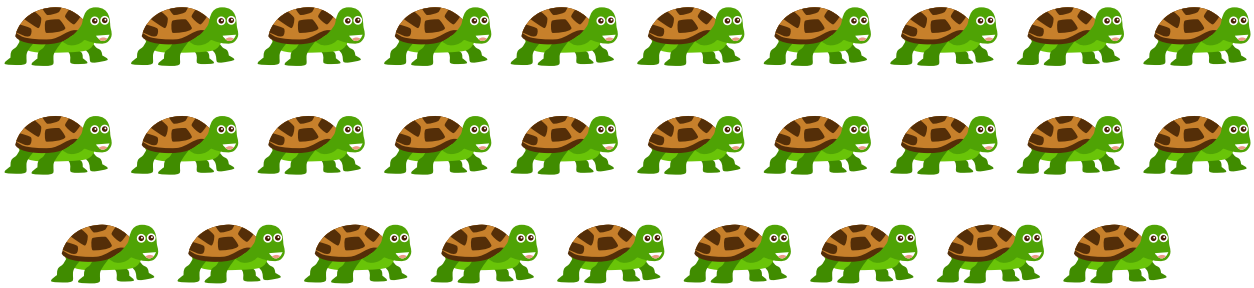

There are ____ turtles.

2)

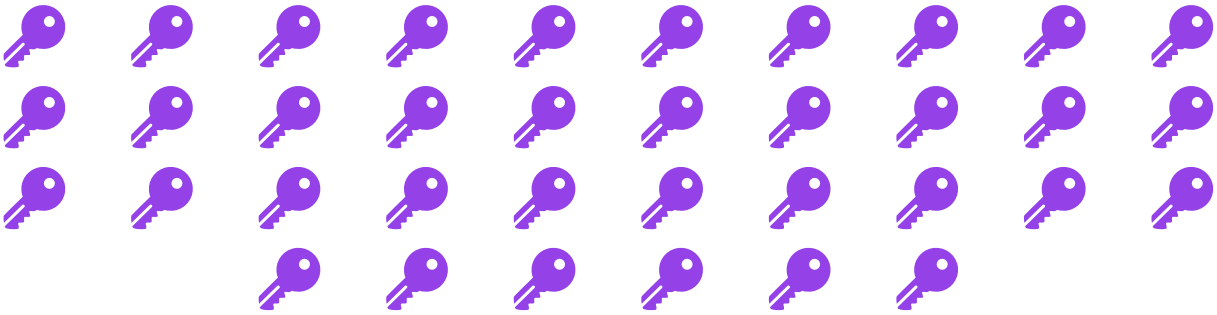

There are ____ keys.

3)

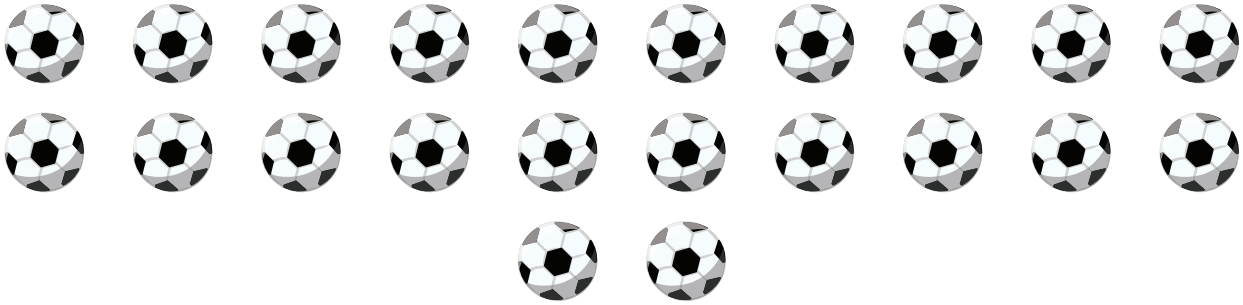

There are ____ footballs.

4)

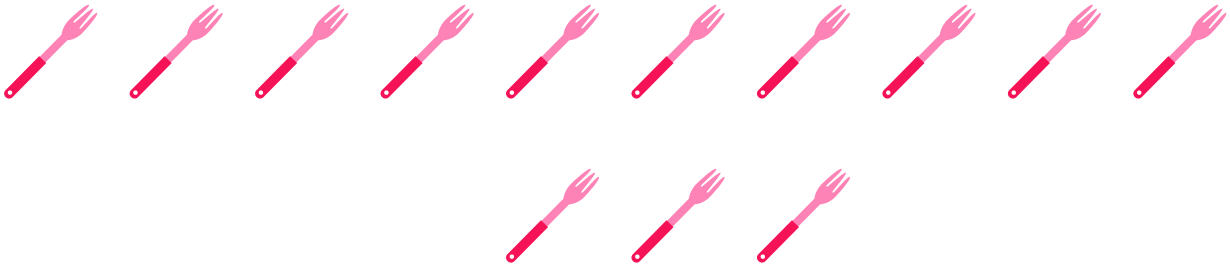

There are ____ forks.

edubuzzkids.com © 2013. All Rights Reserved.