NAME _____ DATE _____

COUNTING BY TENS - UP TO 40

Circle group of 10 and write the number.

1)

There are ____ eggs.

2)

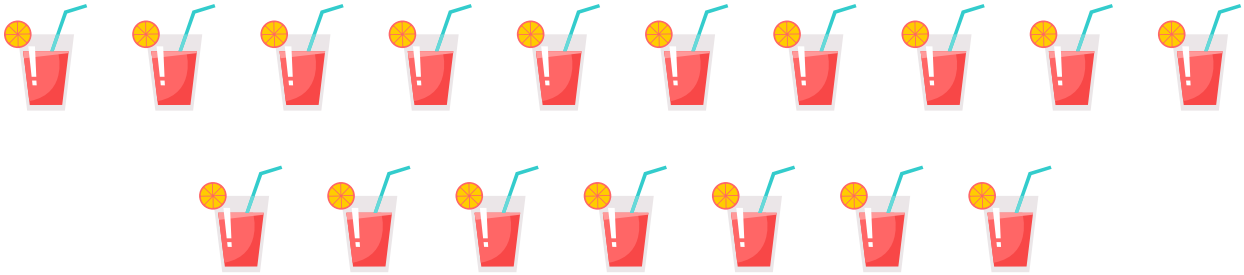

There are ____ drinks.

3)

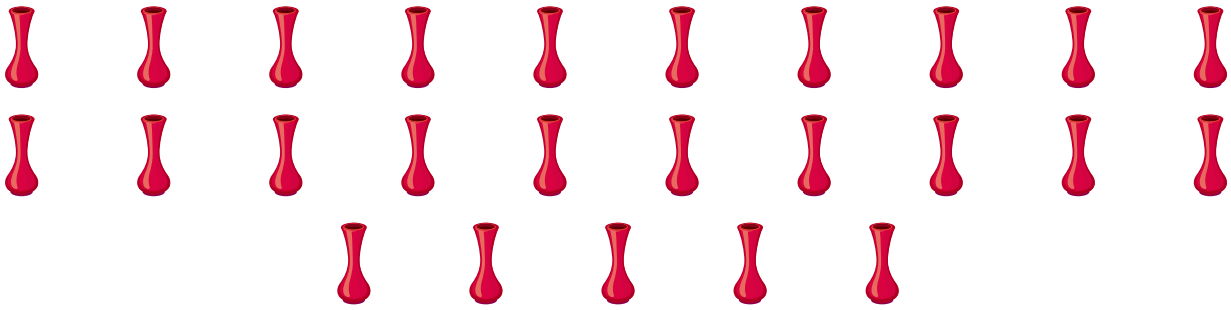

There are ____ vases.

4)

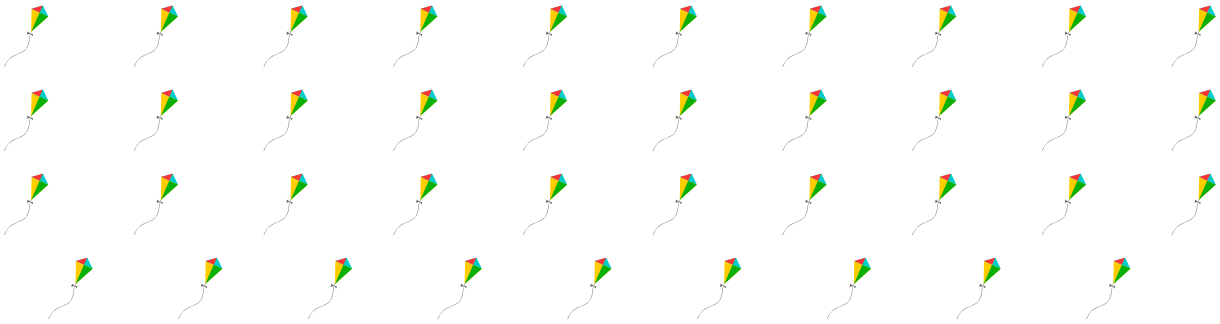

There are ____ kites.

edubuzzkids.com © 2013. All Rights Reserved.