NAME _____ DATE _____

COUNTING OBJECT (USING TENS AND ONES)

Count the number of objects in the following groups and make a number bond to show the tens and ones.

1)

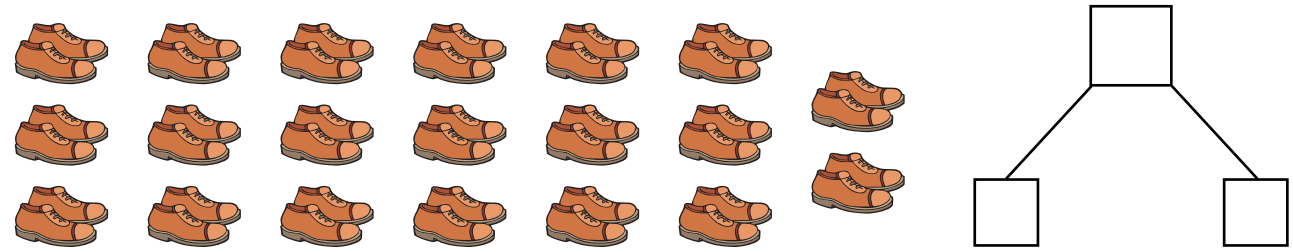

2)

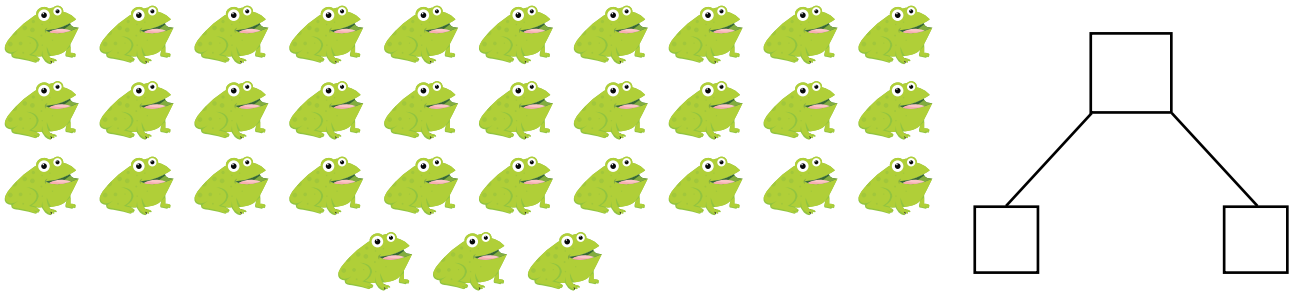

3)

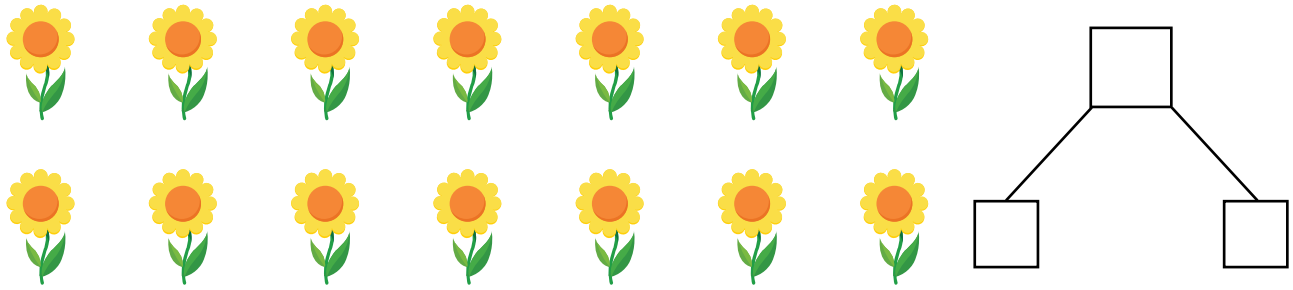

4)

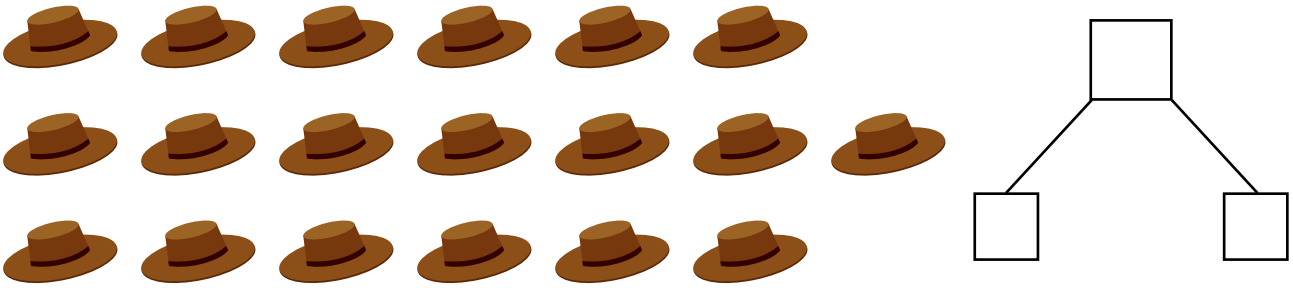

5)

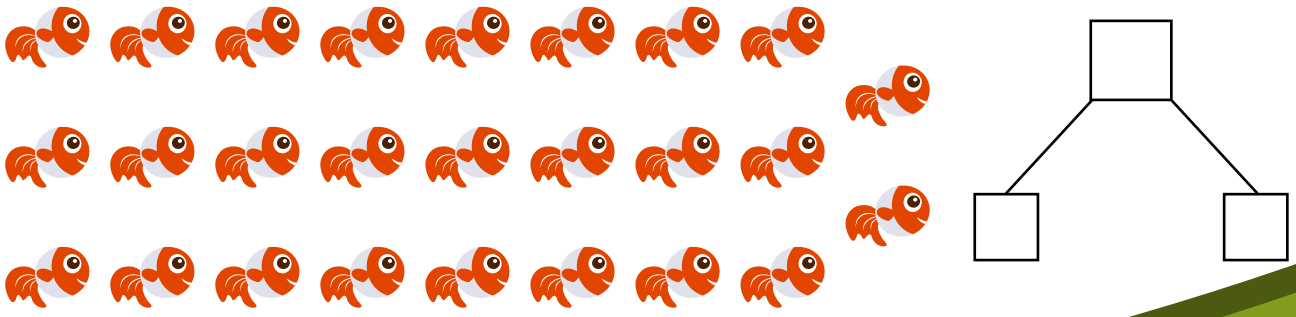

edubuzzkids.com © 2013. All Rights Reserved.