NAME _____ DATE _____

OBSERVING THE OBJECTS

Solve. You may draw or cross off (X) by observing the objects.

1)

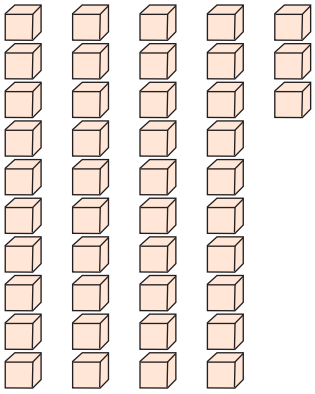

1 less than 43 is ___.

2)

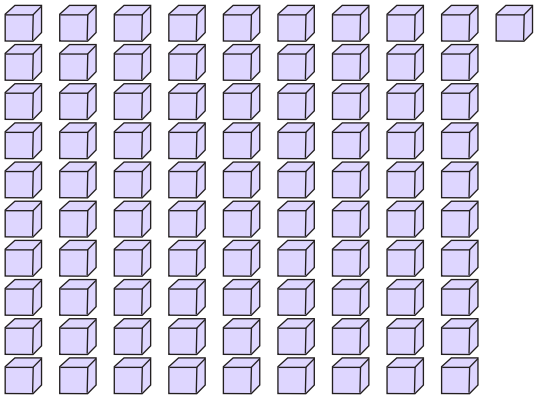

1 more than 91 is ___.

3)

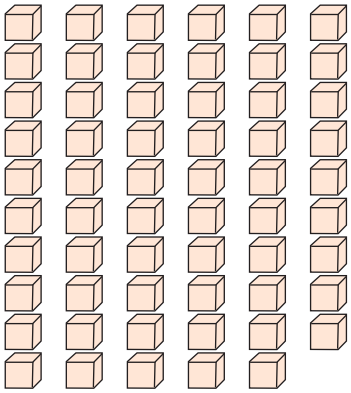

10 less than 59 is ___.

4)

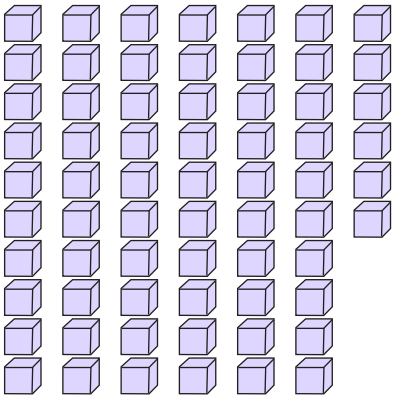

10 more than 66 is ___.

5)

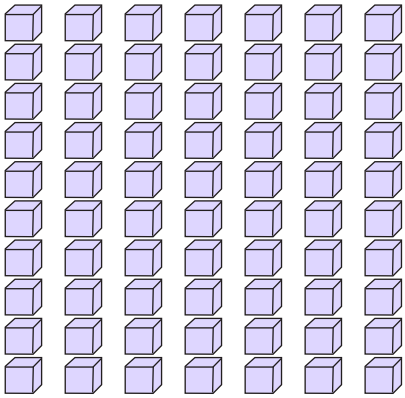

1 more than 70 is ___.

6)

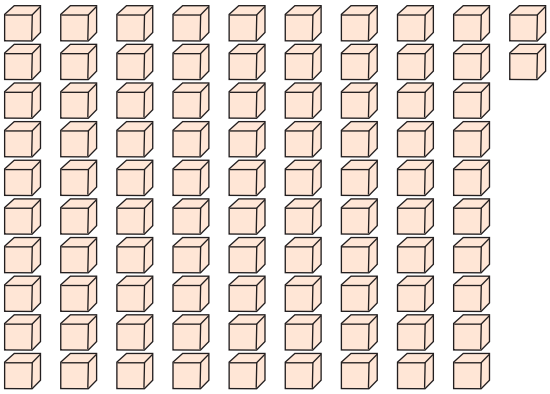

1 less than 92 is ___.

edubuzzkids.com © 2013. All Rights Reserved.