NAME _____ DATE _____

WAYS TO MAKE 4

Use the picture to help you write all of the different ways to make 4 using subtraction.

1)

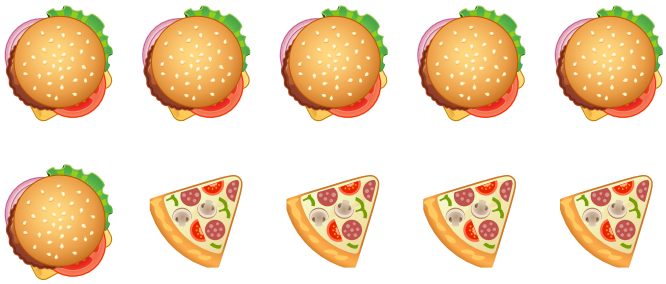

10 – ☐

☐ ☐ → 4

2)

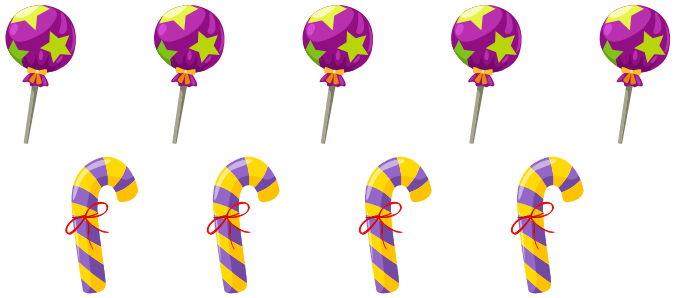

9 – ☐

☐ ☐ → 4

3)

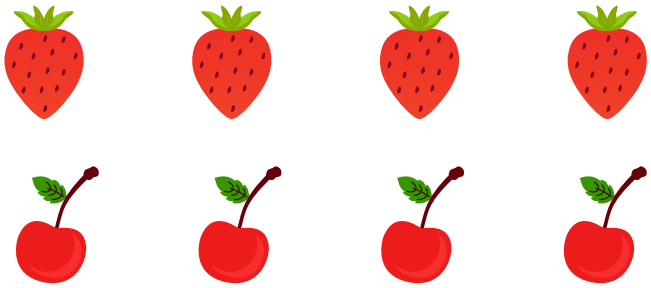

8 – ☐

☐ ☐ → 4

4)

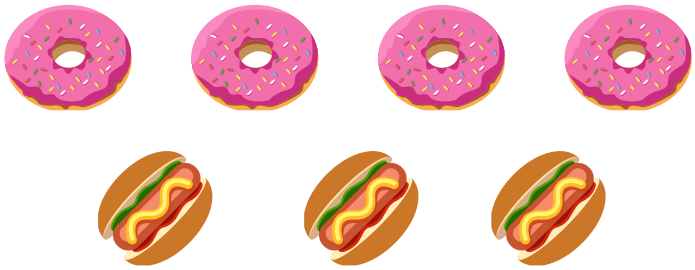

7 – ☐

☐ ☐ → 4

5)

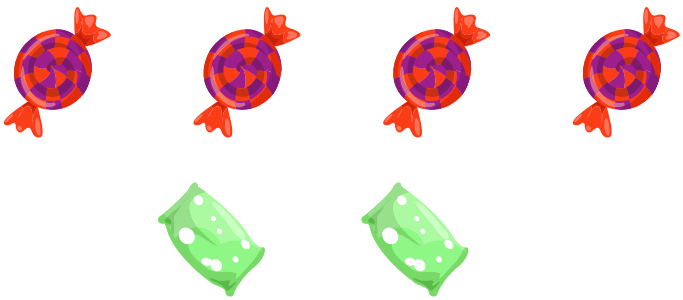

6 – ☐

☐ ☐ → 4

edubuzzkids.com © 2013. All Rights Reserved.