NAME _____ DATE _____

PARTITIONING CIRCLES AND RECTANGLES

Partition circles and rectangles into equal parts and describe those parts as halves, thirds or fourths.

1) Describe the given shaded parts as halves, thirds or fourths.

a)

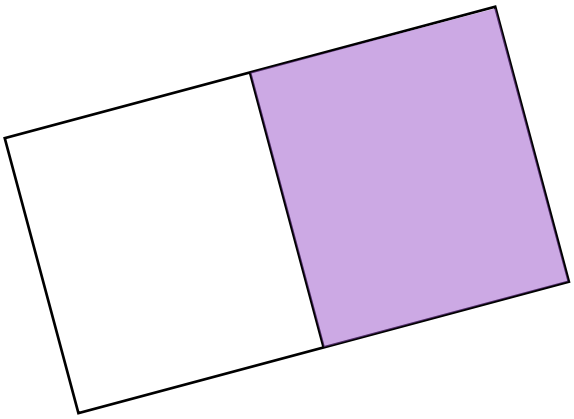

1 half

b)

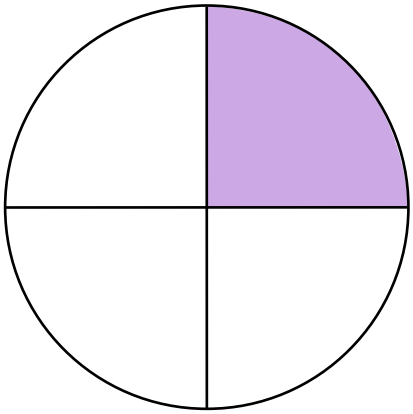

1 _____

c)

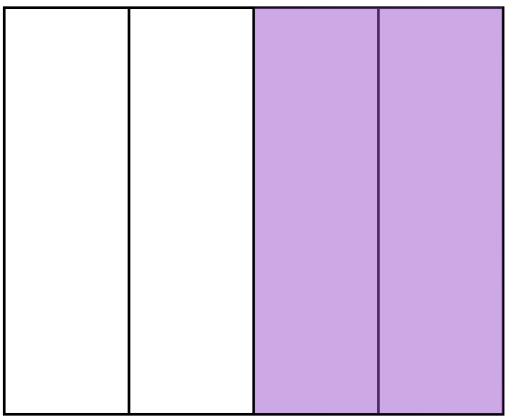

2 _____

d)

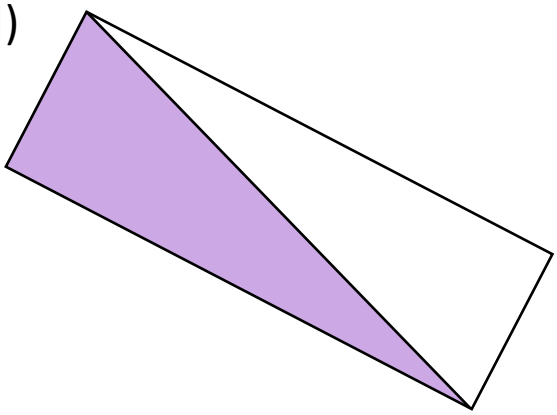

1 ____

e)

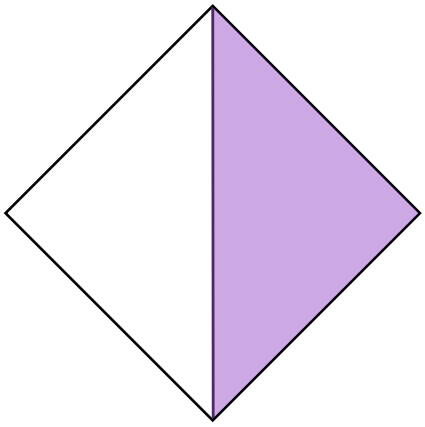

1 ____

f)

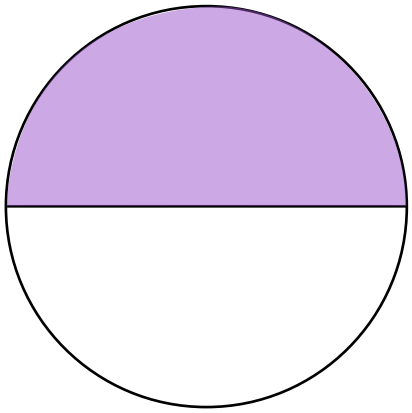

1 ____

edubuzzkids.com © 2015. All Rights Reserved.