NAME _____ DATE _____

ADDITION OR SUBTRACTION

Solve vertically or using mental math. Draw chips on place values chart and unbundle if needed.

1) 800 − 409 = _____

Hundreds	Tens	Ones
100 100 100 100 100 100 100 100	10 10 10 10 10 10 10 10 10 10	1 1 1 1 1 1 1 1 1 1

(OR)

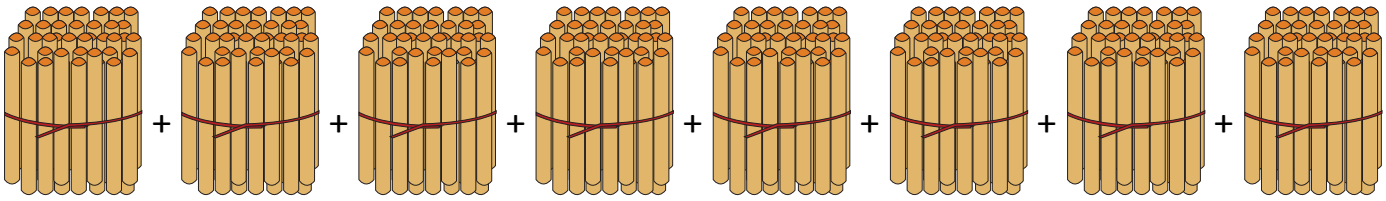

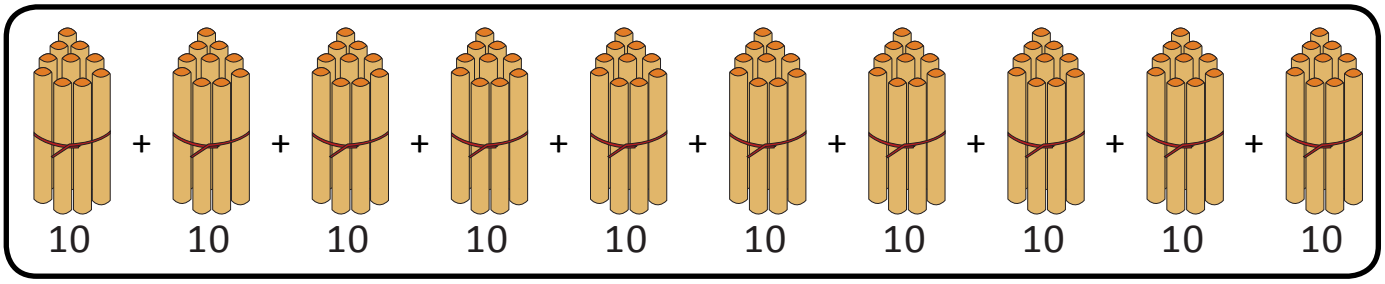

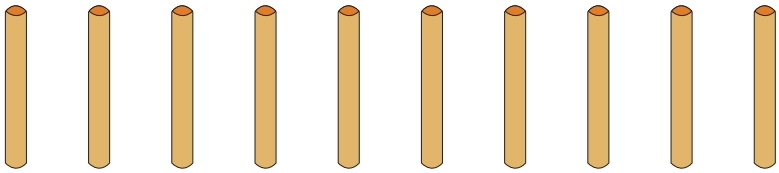

800 − 409 = _____

= _____ + ____ + ___ = _____

edubuzzkids.com © 2015. All Rights Reserved.