NAME _____ DATE _____

ADDITION OR SUBTRACTION

Solve each problem with a written strategy such as a tape diagram, a number bond, the arrow way, the vertical method or chips on place value chart.

The vertical method: (Using disks on the place value chart)

Numbers	Hundreds	Tens	Ones
330	100 100 100	10 10 10	
330 − 170			

330 − 170 = _____ + ____ = _____

Using chips on the place value chart:

Numbers	H	T	O
330	• • •	• • •	
330 − 170			

330 − 170 = _____

edubuzzkids.com © 2015. All Rights Reserved.