NAME _____ DATE _____

APPLICATION OF FRACTIONS TO TELL TIME

Construct a paper clock by partitioning a circle into halves and quarters and tell time to the half hour or quarter hour.

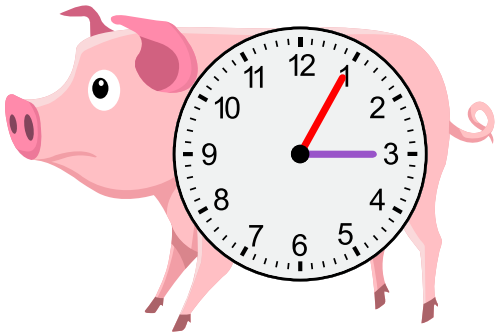

Draw the hour and minute hands on the clocks to match the correct time.

3:05

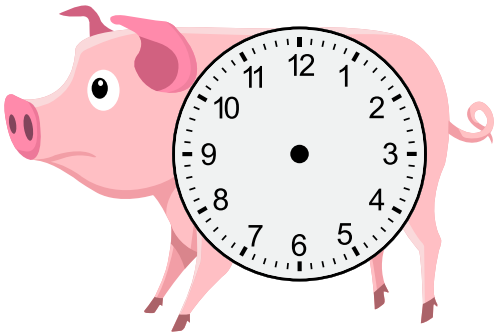

3:35

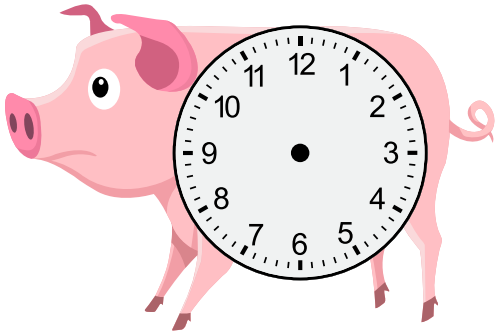

4:10

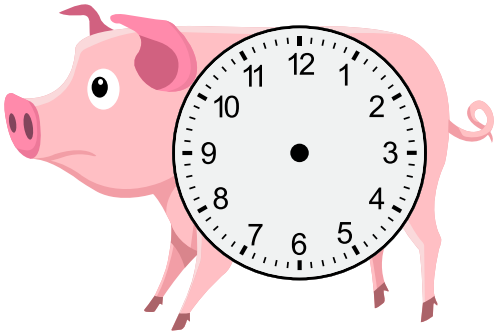

4:40

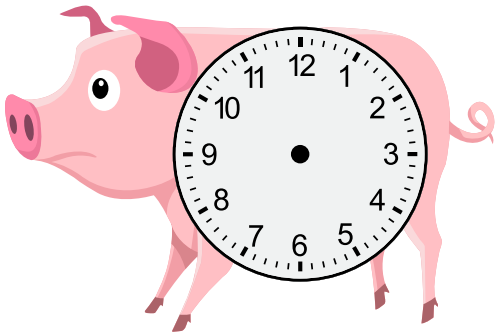

6:25

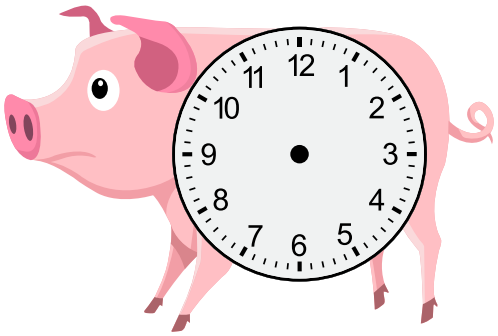

6:55

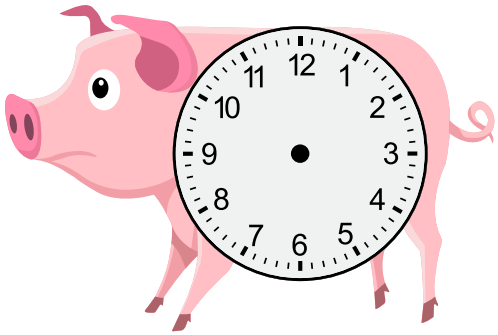

7:20

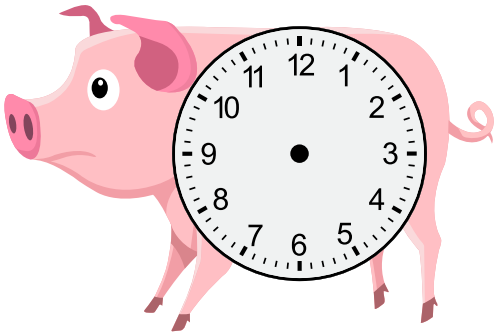

11:40

edubuzzkids.com © 2015. All Rights Reserved.