NAME _____ DATE _____

APPLICATION OF FRACTIONS TO TELL TIME

Construct a paper clock by partitioning a circle into halves and quarters and tell time to the half hour or quarter hour.

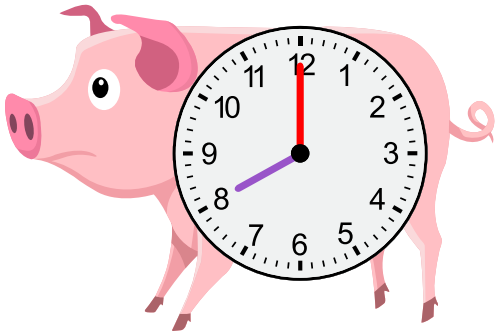

Draw the hour and minute hands on the clocks to match the correct time.

8:00

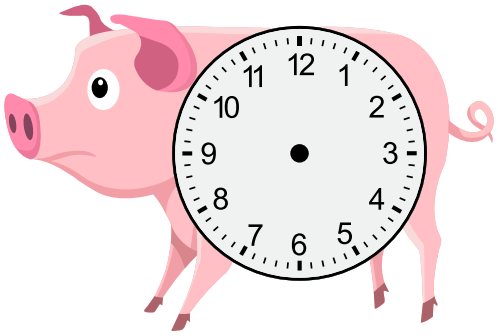

3:50

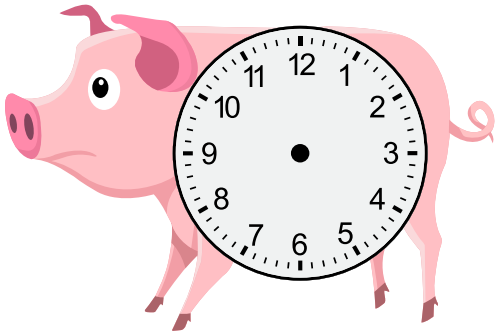

6:05

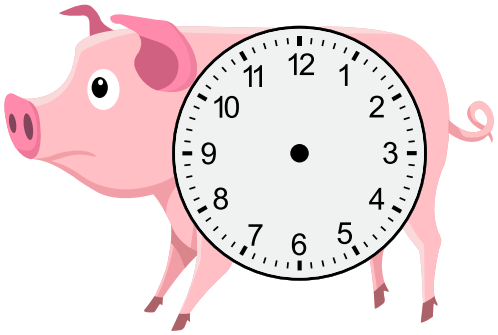

3:55

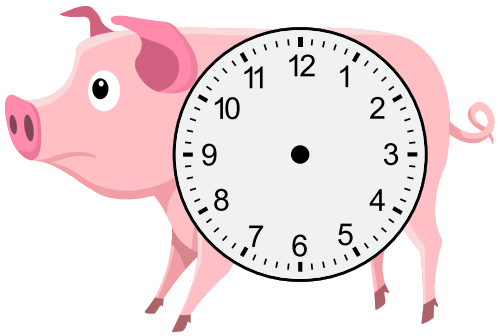

9:20

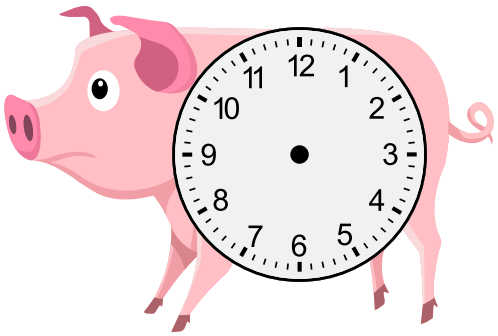

2:20

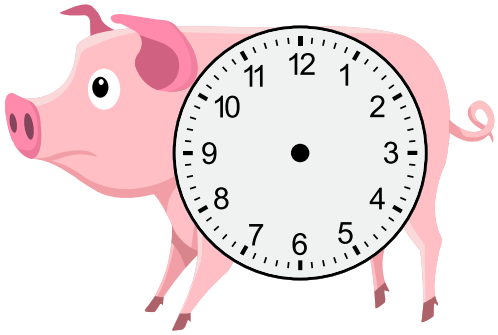

4:50

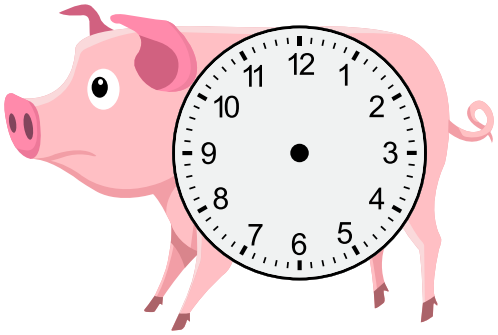

6:55

edubuzzkids.com © 2015. All Rights Reserved.