NAME _____ DATE _____

APPLICATION OF FRACTIONS TO TELL TIME

Construct a paper clock by partitioning a circle into halves and quarters and tell time to the half hour or quarter hour.

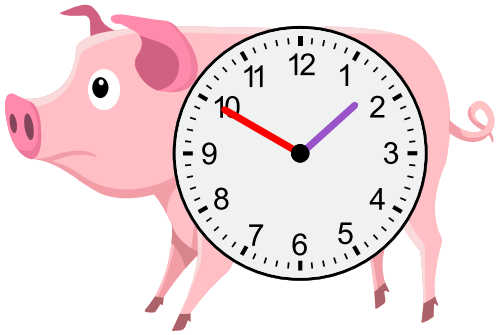

Draw the hour and minute hands on the clocks to match the correct time.

1:50

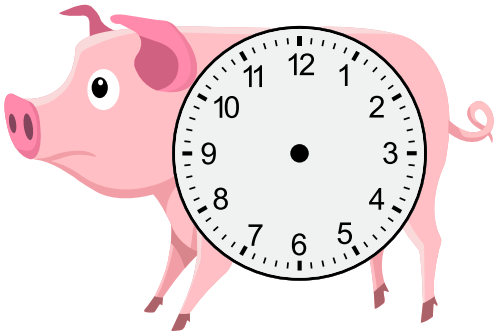

2:05

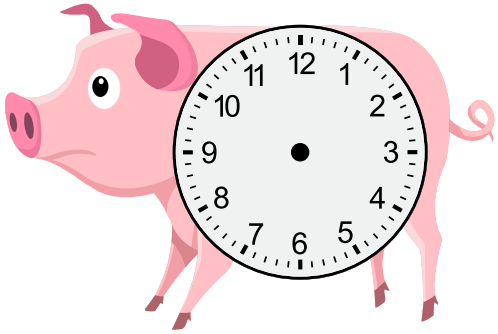

8:25

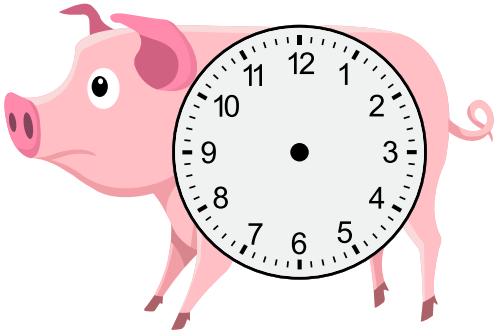

3:25

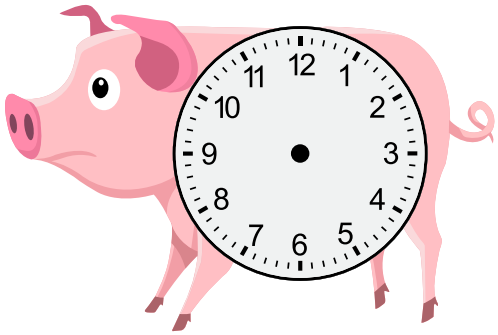

4:40

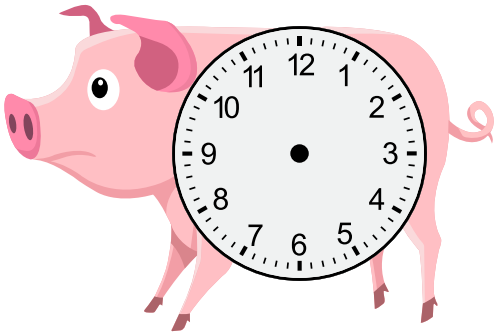

5:35

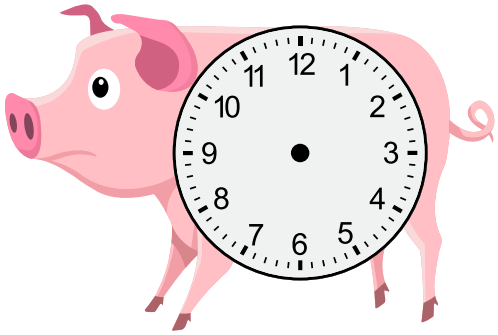

7:45

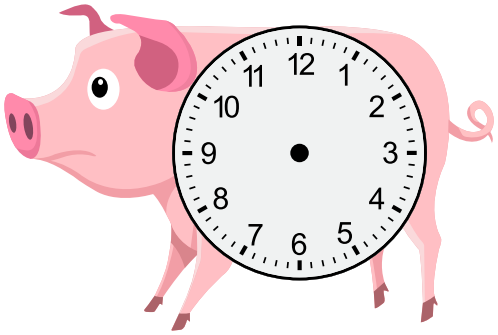

9:45

edubuzzkids.com © 2015. All Rights Reserved.