NAME _____ DATE _____

APPLICATION OF FRACTIONS TO TELL TIME

Construct a paper clock by partitioning a circle into halves and quarters and tell time to the half hour or quarter hour.

What time is it?

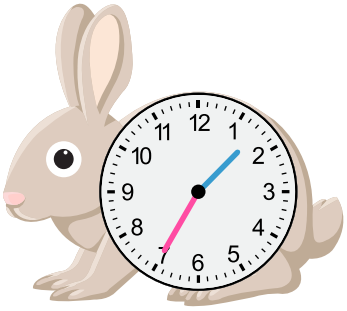

_____

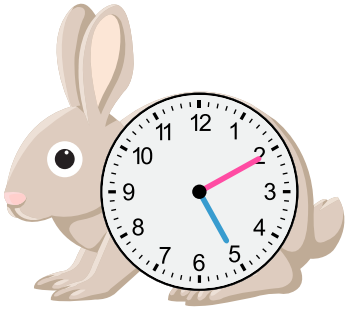

_____

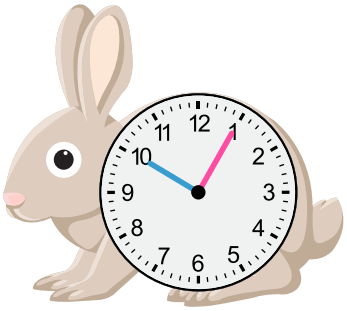

_____

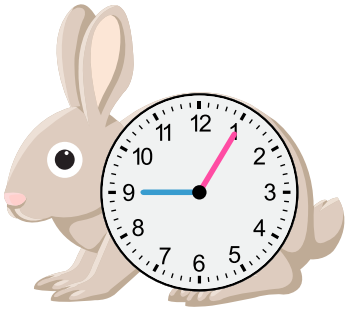

9:05

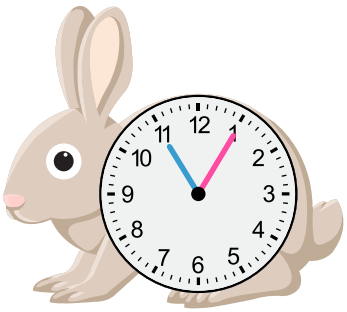

_____

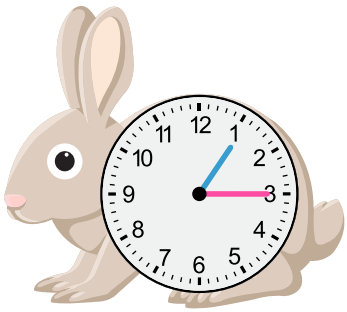

1:15

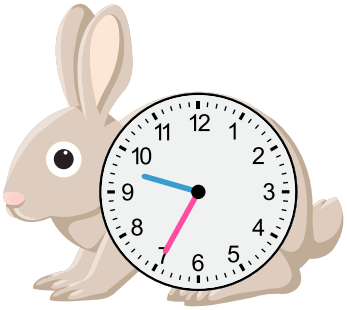

_____

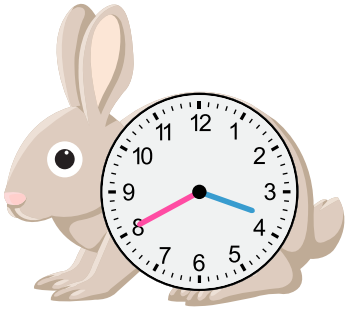

3:40

edubuzzkids.com © 2015. All Rights Reserved.