NAME _____ DATE _____

# APPLICATION OF FRACTIONS TO TELL TIME

**Construct a paper clock by partitioning a circle into halves and quarters and tell time to the half hour or quarter hour.**

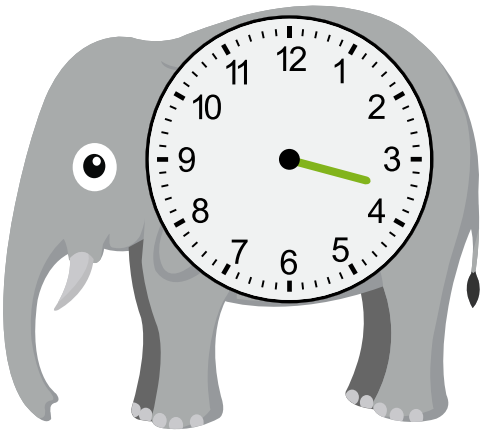

Draw the minute hand on the clock to show the correct time.

3:30

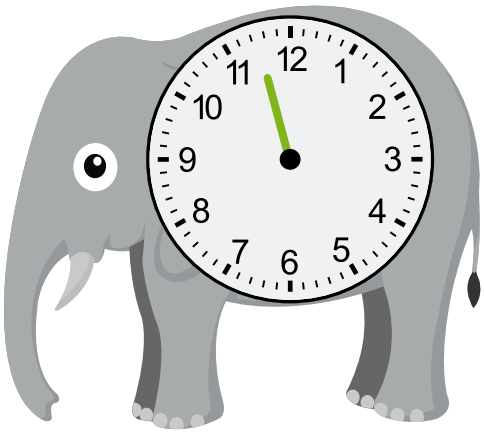

11:45

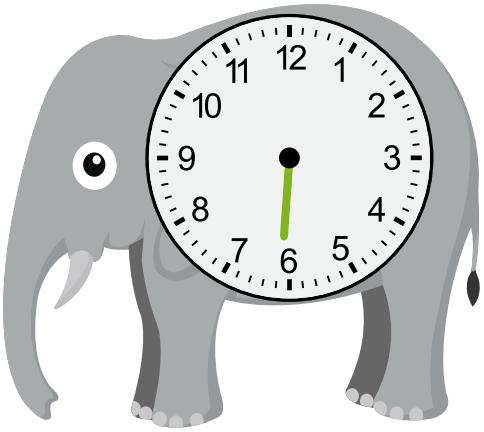

6:15

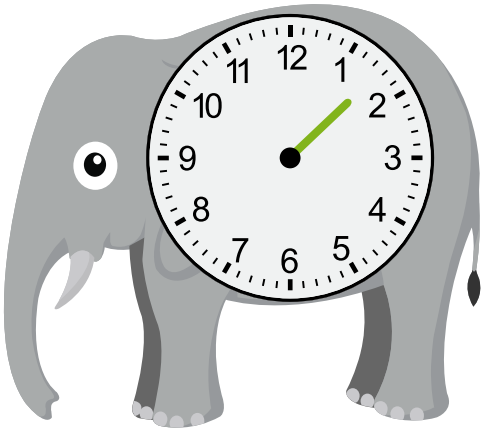

1:45

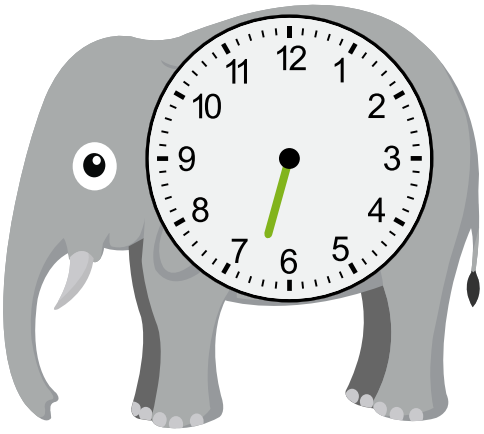

6:30

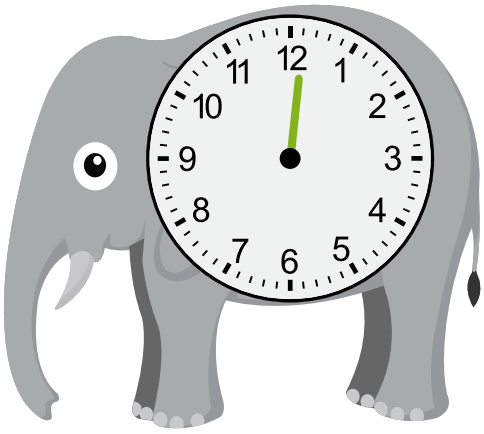

12:15

edubuzzkids.com © 2015. All Rights Reserved.