NAME _____ DATE _____

FOUNDATION OF MULTIPLICATION/DIVISION

Use manipulation to create equal groups.

1)

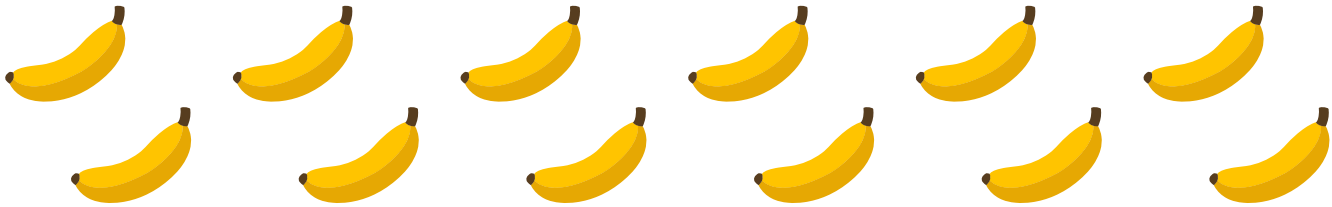

Re - draw 12 bananas into 3 equal groups.

Solution:

3 groups of ___ bananas.

---

2)

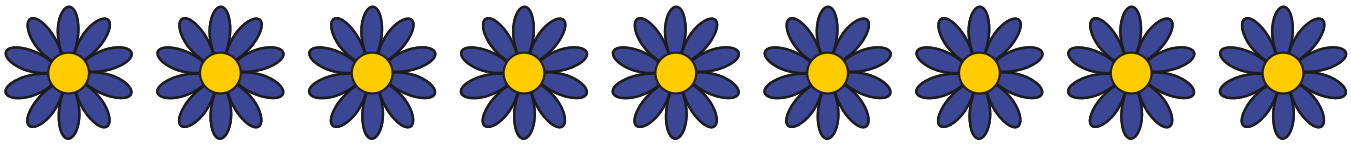

Re - draw the flowers to make each of the 3 groups have an equal number.

Solution:

3 groups of ___ flowers = ___ flowers.

edubuzzkids.com © 2015. All Rights Reserved.