NAME _____ DATE _____

BUNDLE AND COUNT

Count up to 1000 on the place value chart. See the following example.

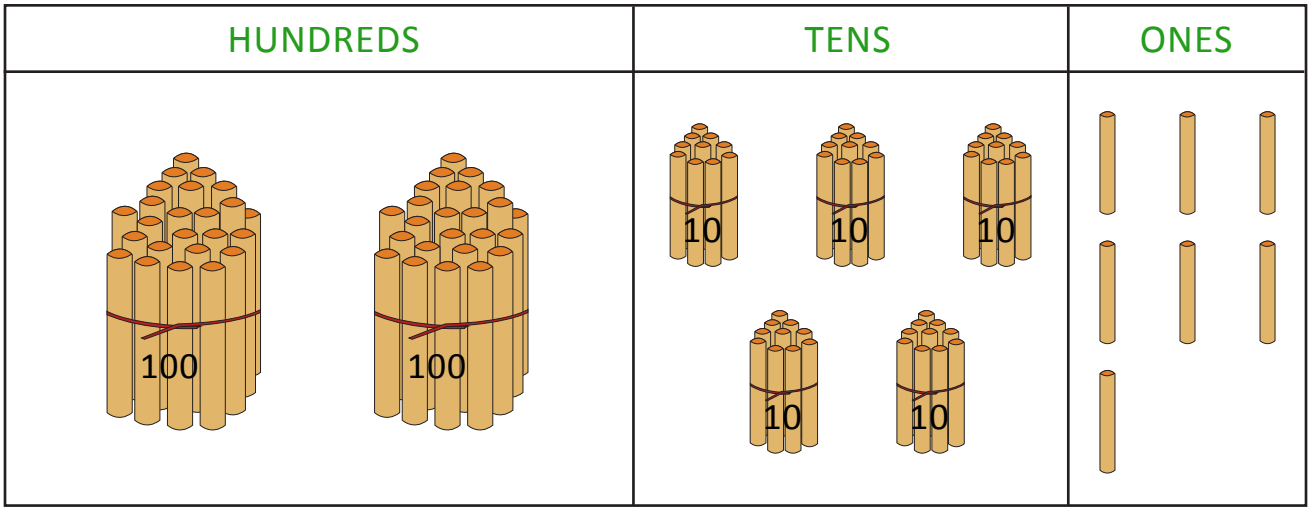

Example:

Marcos used the place value chart to count bundles. How many sticks does Marcos have in all?

Marcos has 257 sticks.

Do the following work as given in the example.

1.

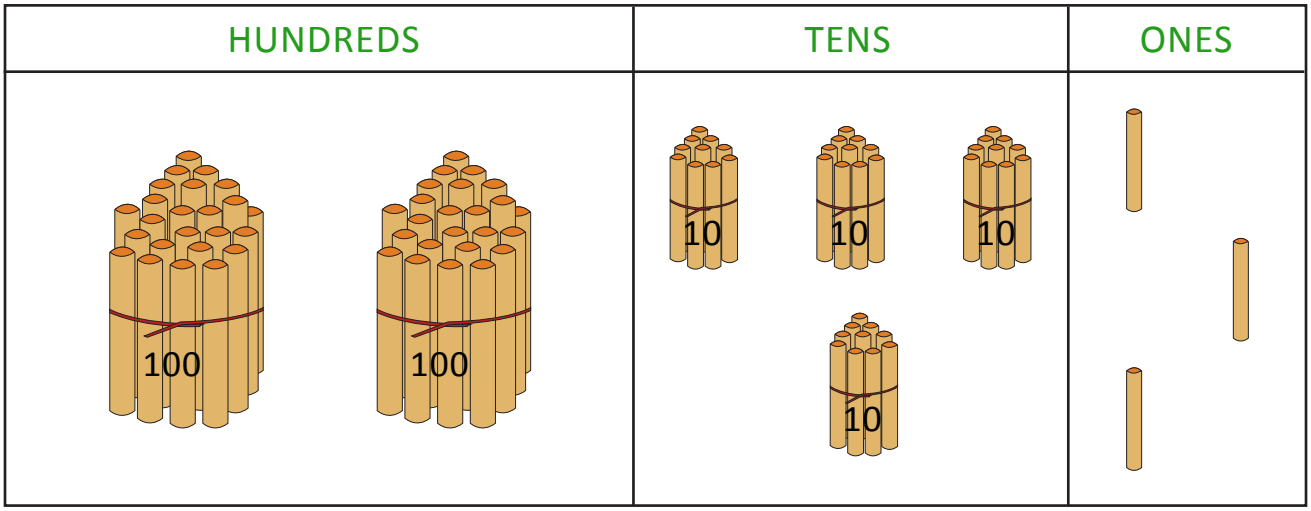

Narendra used the place value chart to count bundles. How many sticks does Narendra have in all?

Narendra has ____ sticks.

edubuzzkids.com © 2015. All Rights Reserved.